FINAL JEE–MAIN EXAMINATION – APRIL, 2023

(Held On Thursday 06th April, 2023) **TIME : 9 : 00 AM to 12 : 00 NOON**

MATHEMATICS **TEST PAPER WITH SOLUTION**

SECTION-A

1. Let $5f(x)+4f\left(\frac{1}{x}\right)=\frac{1}{x}+3, x>0$. Then $18\int_1^2 f(x)dx$ is equal to:

(1) $10\log_e 2-6$

(2) $10\log_e 2+6$

(3) $5\log_e 2+3$

(4) $5\log_e 2-3$

Official Ans. by NTA (1)

Sol. $5f(x)+4f\left(\frac{1}{x}\right)=\frac{1}{x}+3$ .....(1)

replace $x\to\frac{1}{x}$

$5f\left(\frac{1}{x}\right)+4f(x)=x+3$ .....(2)

Eq. (1) × 5 – eq. (2) × 4

$f(x)=\frac{1}{9}\left(\frac{5}{x}-4x+3\right)$

$I=18\int_1^2\frac{1}{9}\left(\frac{5}{x}-4x+3\right)dx = 10\log_e 2-6$

2. A pair of dice is thrown 5 times. For each throw, a total of 5 is considered a success. If the probability of at least 4 successes is $\frac{k}{3^{11}}$, then k is equal to

(1) 82

(2) 123

(3) 164

(4) 75

Official Ans. by NTA (2)

Sol. Probability of success $=\frac{1}{9}=p$

Probability of failure $q=\frac{8}{9}$

P(at least 4 success) = P (4 success) + P (5 success)

$={}^5C_4\,p^4q+{}^5C_5\,p^5=\frac{41}{3^{10}}=\frac{123}{3^{11}}$

k = 123

3. If ${}^{2n}C_3:{}^nC_3=10:1$, then the ratio $(n^2+3n):(n^2-3n+4)$ is

(1) 35: 16

(2) 65:37

(3) 27:11

(4) 2:1

Official Ans. by NTA (4)

Sol. $\frac{{}^{2n}C_3}{{}^nC_3}=10\Rightarrow\frac{2n(2n-1)(2n-2)}{n(n-1)(n-2)}=10$

n = 8

So $(n^2+3n):(n^2-3n+4)=2$

4. If the ratio of the fifth term from the begining to the fifth term from the end in the expansion of $\left(\sqrt[4]{2}+\frac{1}{\sqrt[4]{3}}\right)^n$ is $\sqrt{6}:1$, then the third term from the beginning is:

(1) $60\sqrt{2}$

(2) $60\sqrt{3}$

(3) $30\sqrt{2}$

(4) $30\sqrt{3}$

Official Ans. by NTA (2)

Sol. $\frac{{}^nC_4\,2^{\frac{n-4}{4}}.\left(3^{\frac{-1}{4}}\right)^4}{{}^nC_4\,3^{-\left(\frac{n-4}{4}\right)}.\left(2^{\frac{1}{4}}\right)^4}=\frac{\sqrt{6}}{1}$

$\Rightarrow n=10$

So $T_3={}^{10}C_2\;2^{\frac{1}{4}.8}.3^{-\frac{1}{4}.2}=\frac{45.4}{\sqrt{3}}=60\sqrt{3}$

5. Let $\vec{a}=2\hat{i}+3\hat{j}+4\hat{k}$, $\vec{b}=2\hat{i}-2\hat{j}-2\hat{k}$ and $\vec{c}=-\hat{i}+4\hat{j}+3\hat{k}$. If $\vec{d}$ is a vector perpendicular to both $\vec{b}$ and $\vec{c}$ and $\vec{a}.\vec{d}=18$, Then $|\vec{a}\times\vec{d}|^2$ is equal to

(1) 640

(2) 760

(3) 680

(4) 720

Official Ans. by NTA (4)

Sol. $a = \lambda\left(b \times c\right)$

$$\vec{b} \times \vec{c} = \begin{vmatrix} \hat{i} & \hat{j} & \hat{k} \\ 1 & -2 & -2 \\ -1 & 4 & 3 \end{vmatrix} = 2\hat{i} - \hat{j} + 2\hat{k}$$

$\vec{d} = \lambda\left(2\hat{i} - \hat{j} + 2\hat{k}\right)$

$\vec{a}.\vec{d} = 18$

$\lambda = 2$

So $\vec{d} = 2\left(2\hat{i} - \hat{j} + 2\hat{k}\right)$

$$\vec{d} \times \vec{a} = \begin{vmatrix} \hat{i} & \hat{j} & \hat{k} \\ 4 & -2 & 4 \\ 2 & 3 & 4 \end{vmatrix} = -20\hat{i} - 8\hat{j} + 16\hat{k}$$

$\left|\vec{d} \times \vec{a}\right|^2 = 720$

6. The straight lines l_1 and l_2 pass through the origin and trisect the line segment of the line L: $9x + 5y = 45$ between the axes. If m_1 and m_2 are the slopes of the lines l_1 and l_2,then the point of intersection of the line $y = (m_1 + m_2)x$ with L lies on

(1) $6x + y = 10$

(2) $6x - y = 15$

(3) $y - x = 5$

(4) $y - 2x = 5$

Official Ans. by NTA (3)

Sol.

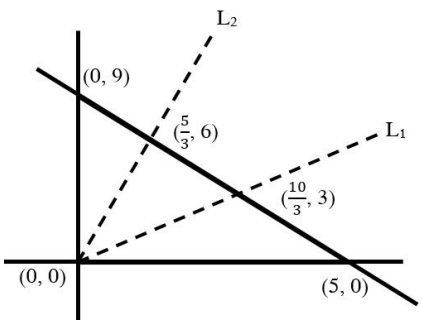

$m_{L_1} = \frac{3.3}{10} = \frac{9}{10}$

$m_{L_2} = \frac{6.3}{5} = \frac{18}{5}$

$y = (m_1 + m_2)x$

$y = \frac{9}{2}x$

Point of intersection with L is $\left(\frac{10}{7}, \frac{45}{7}\right)$

7. From the top A of a vertical wall AB of height 30 m, the angles of depression of the top P and bottom Q of a vertical tower PQ are 15° and 60° respectively. B and Q are on the same horizontal level. If C is a point on AB such that CB = PQ, then the area (in m^2) of the quadrilateral BCPQ is equal to

(1) $600\left(\sqrt{3} - 1\right)$

(2) $300\left(\sqrt{3} + 1\right)$

(3) $200\left(3 - \sqrt{3}\right)$

(4) $300\left(\sqrt{3} - 1\right)$

Official Ans. by NTA (1)

Sol.

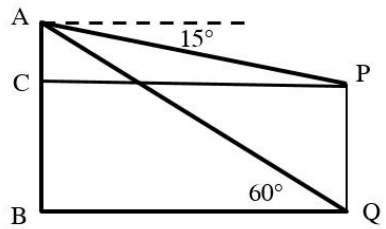

$\tan 60° = \sqrt{3} = \frac{30}{BQ}$

$BQ = 10\sqrt{3}m = CP$

$\tan 15° = 2 - \sqrt{3} = \frac{AC}{CP}$

$AC = 10\sqrt{3}\left(2 - \sqrt{3}\right)$

Area = $10\sqrt{3}\left(60 - 20\sqrt{3}\right) = 600\left(\sqrt{3} - 1\right)$

8. The sum of the first 20 terms of the series 5 +11 + 19+ 29 + 41 + ... is

(1) 3450

(2) 3250

(3) 3420

(4) 3520

Official Ans. by NTA (4)

Sol. $S_{20} = 5 + 11 + 19 + 29 + \ldots\ldots$

Let $T_r = ar^2 + br + c$

$T_1 = a + b + c = 5$

$T_2 = 4a + 2b + c = 11$

$T_3 = 9a + 3b + c = 19$

$a = 1, b = 3, c = 1$

Hence $S_{20} = \sum_{r=1}^{20} r^2 + 3\sum_{r=1}^{20} r + \sum_{r=1}^{20} 1 = 3520$

9. The mean and variance of a set of 15 numbers are 12 and 14 respectively. The mean and variance of another set of 15 numbers are 14 and σ^2 respectively. If the variance of all the 30 numbers in the two sets is 13, then σ^2 is equal to

(1) 9

(2) 12

(3) 11

(4) 10

Official Ans. by NTA (4)

Sol. **Combine var. =** $\frac{n_1\sigma^2 + n_2\sigma^2}{n_1 + n_2} + \frac{n_1 n_2 (m_1 - m_2)^2}{(n_1 + n_2)^2}$

$$13 = \frac{15.14 + 15.\sigma^2}{30} + \frac{15.15(12-14)^2}{30 \times 30}$$

$$13 = \frac{14 + \sigma^2}{2} + \frac{4}{4}$$

$$\sigma^2 = 10$$

10. Let $A = [a_{ij}]_{2\times 2}$ where $a_{ij} \neq 0$ for all i, j and $A^2 = I$. Let a be the sum of all diagonal elements of A and $b = |A|$, then $3a^2 + 4b^2$ is equal to

(1) 7

(2) 14

(3) 3

(4) 4

Official Ans. by NTA (4)

Sol. Let $A = \begin{bmatrix} p & q \\ r & s \end{bmatrix}$

$$A^2 = \begin{bmatrix} p^2 + qr & pq + qs \\ pr + rs & qs + s^2 \end{bmatrix}$$

$\Rightarrow p^2 + qr = 1$ (1) $pq + qs = 0 \Rightarrow q(p+s) = 0$ (3)

$\Rightarrow s^2 + qr = 1$ (2) $pr + rs = 0 \Rightarrow r(p+s) = 0$ (4)

Equation (1) – equation (2)

$p^2 = s^2 \Rightarrow p + s = 0$

Now $3a^2 + 4b^2$

$= 3(p+s)^2 + 4(ps - qr)^2$

$= 3.0 + 4\left(-p^2 - qr\right)^2 = 4\left(p^2 + qr\right)^2 = 4$

11. Let $I(x) = \int \frac{x^2 \; x\sec^2 x + \tan x}{(x\tan x + 1)^2} dx$. If I(0) = 0 the I $\left(\frac{\pi}{4}\right)$ is equal to

(1) $\log_e \frac{(x+4)^2}{16} - \frac{\pi^2}{4(\pi+4)}$

(2) $\log_e \frac{(x+4)^2}{16} + \frac{\pi^2}{4(\pi+4)}$

(3) $\log_e \frac{(x+4)^2}{32} - \frac{\pi^2}{4(\pi+4)}$

(4) $\log_e \frac{(x+4)^2}{32} + \frac{\pi^2}{4(\pi+4)}$

Official Ans. by NTA (3)

Sol. $I(x) = \int \frac{x^2 (x\sec^2 x + \tan x)}{(x\tan x + 1)^2} dx$

Let xtan x + 1= t

$$I = x^2\left(\frac{-1}{x\tan x + 1}\right) + \int \frac{2x}{x\tan x + 1} dx$$

$$I = x^2\left(\frac{-1}{x\tan x + 1}\right) + 2\int \frac{x\cos x}{x\sin x + \cos x} dx$$

$$I = x^2\left(\frac{-1}{x\tan x + 1}\right) + 2\ln|x\sin x + \cos x| + C$$

As $I(0) = 0 \Rightarrow C = 0$

$$I\left(\frac{\pi}{4}\right) = \ln\left(\frac{(\pi+4)^2}{32}\right) - \frac{\pi^2}{4(\pi+4)}$$

12. If the equation of the plane passing through the line of intersection of the planes 2x – y + z = 3, 4x– 3y +5z + 9 = 0 and parallel to the line $\frac{x+1}{-2} = \frac{y+3}{4} = \frac{z-2}{5}$ is ax + by + cz + 6 = 0. then a + b + c is equal to

(1) 14

(2) 12

(3) 13

(4) 15

Official Ans. by NTA (1)

Sol. **Equation of family of plane**

$(2x-y+z-3) + \lambda(4x-3y+5z+9)=0$

$x(2+4\lambda)-y(1+3\lambda)+z(1+5\lambda)-3+9\lambda=0$

Parallel to the line

$-2(2+4\lambda)-(1+3\lambda)4+(1+5\lambda)5=0$

$5\lambda=3$

$\lambda=\frac{3}{5}$

equation of plane

$11x-7y+10z+6=0$

a + b + c = 14

13. Statement $(P\Rightarrow Q)\wedge(R\Rightarrow Q)$ is logically equivalent to

(1) $(P\vee R)\Rightarrow Q$

(2) $(P\Rightarrow R)\wedge(Q\Rightarrow R)$

(3) $(P\Rightarrow R)\vee(Q\Rightarrow R)$

(4) $(P\wedge R)\Rightarrow Q$

Official Ans. by NTA (1)

Sol. $(P\Rightarrow Q)\wedge(R\Rightarrow Q)$

We known that $P\Rightarrow Q \equiv \sim P\vee Q$

$\Rightarrow(\sim P\vee Q)\wedge(\sim R\vee Q)$

$\Rightarrow(\sim P\wedge\sim R)\vee Q$

$\Rightarrow\sim(P\vee R)\vee Q$

$\Rightarrow(P\vee R)\Rightarrow Q$

14. The sum of all the roots of the equation $|x^2-8x+15|-2x+7=0$ is:

(1) $9+\sqrt{3}$

(2) $11+\sqrt{3}$

(3) $9-\sqrt{3}$

(4) $11-\sqrt{3}$

Official Ans. by NTA (1)

Sol. **For** $x\le 3$ or $x\ge 5$

$x^2-8x+15-2x+7=0$

$x=5+\sqrt{3}$

For $3<x<5$, $x^2-8x+15+2x-7=0$

x = 4

Hence sum $=9+\sqrt{3}$

15. Let $a_1, a_2, a_3. ...a_n$ be n positive consecutive terms of an arithmetic progression. If d > 0 is its common difference, then

$$\lim_{n\to\infty}\sqrt{\frac{d}{n}}\left(\frac{1}{\sqrt{a_1}+\sqrt{a_2}}+\frac{1}{\sqrt{a_2}+\sqrt{a_3}}+.....+\frac{1}{\sqrt{a_{n-1}}+\sqrt{a_n}}\right)$$

(1) 1

(2) $\sqrt{d}$

(3) $\frac{1}{\sqrt{d}}$

(4) 0

Official Ans. by NTA (1)

Sol. $$\lim_{n\to\infty}\sqrt{\frac{d}{n}}\left(\frac{1}{\sqrt{a_1}+\sqrt{a_2}}+\frac{1}{\sqrt{a_2}+\sqrt{a_3}}+.....+\frac{1}{\sqrt{a_{n-1}}+\sqrt{a_n}}\right)$$

On rationalising each term

$$\lim_{n\to\infty}\sqrt{\frac{d}{n}}\left(\frac{\sqrt{a_n}-\sqrt{a_1}}{d}\right)$$

$$\lim_{n\to\infty}\sqrt{\frac{d}{n}}\left(\frac{(n-1)d}{\left(\sqrt{a_n}+\sqrt{a_1}\right)d}\right)=1$$

16. If the system of equations

x + y + az = b

2x + 5y + 2z = 6

x + 2y + 3z = 3

has infinitely many solutions, then 2a + 3b is equal to

(1) 23

(2) 28

(3) 25

(4) 20

Official Ans. by NTA (1)

Sol. $\Delta=\begin{vmatrix}1&1&a\\2&5&2\\1&2&3\end{vmatrix}=0\Rightarrow 11-4-a=0$

a = 7

$\Delta_1=\begin{vmatrix}b&1&a\\6&5&2\\3&2&3\end{vmatrix}=0\Rightarrow 11b-12-21=0$

b = 3

2a + 3b = 23

17. If $2x^y + 3y^x = 20$, then $\frac{dy}{dx}$ at (2, 2) is equal to

(1) $-\left(\frac{3+\log_e 8}{2+\log_e 4}\right)$ (2) $-\left(\frac{2+\log_e 8}{3+\log_e 4}\right)$

(3) $-\left(\frac{3+\log_e 16}{4+\log_e 8}\right)$ (4) $-\left(\frac{3+\log_e 4}{2+\log_e 8}\right)$

Official Ans. by NTA (2)

Sol. $2x^y + 3y^x = 20$

$$2x^y\left[\frac{y}{x}+(\ln x)\,y'\right]+3y^x\left[\frac{xy'}{y}+\ln y\right]=0$$

$$y'=\frac{-(12\ln 2+8)}{12+8\ln 2}=-\left(\frac{2+\log_e 8}{3+\log_e 4}\right)$$

18. One vertex of a rectangular parallelopiped is at the origin O and the lengths of its edges along x, y and z axes are 3, 4 and 5 units respectively. Let P be the vertex (3, 4, 5). Then the shortest distance between the diagonal OP and an edge parallel to z axis, not passing through O or P is:

(1) $\frac{12}{\sqrt{5}}$ (2) $\frac{12}{5\sqrt{5}}$

(3) $12\sqrt{5}$ (4) $\frac{12}{5}$

Official Ans. by NTA (4)

Sol Equation of OP is $\frac{x}{3}=\frac{y}{4}=\frac{z}{5}$

$a_1 = (0, 0, 0)$ $a_2 = (3, 0, 5)$

$b_1 = (3, 4, 5)$ $b_2 = (0, 0, 1)$

Equation of edge parallel to z axis

$$\frac{x-3}{0}=\frac{y-0}{0}=\frac{z-5}{1}$$

$$S.D=\frac{(\vec{a}_2-\vec{a}_1).(\vec{b}_1\times\vec{b}_2)}{|\vec{b}_1\times\vec{b}_2|}$$

$$\frac{\begin{vmatrix}3&0&5\\3&4&5\\0&0&1\end{vmatrix}}{\left\|\begin{matrix}\hat{i}&\hat{j}&\hat{k}\\3&4&5\\0&0&1\end{matrix}\right\|}=\frac{3(4)}{|4\hat{i}-3\hat{j}|}=\frac{12}{5}$$

19. Let the position vectors of the points A, B, C and D be $5\hat{i}+5\hat{j}+2\lambda\hat{k},\ \hat{i}+2\hat{j}+3\hat{k},\ -2\hat{i}+\lambda\hat{j}+4\hat{k}$ and $-\hat{i}+5\hat{j}+6\hat{k}$. Let the set $S=\{\lambda\in\mathbb{R}:$ The points A, B, C and D are coplanar$\}$. Then $\sum_{\lambda\in S}(\lambda+2)^2$ is equal to

(1) 41 (2) 25

(3) 13 (4) $\frac{37}{2}$

Official Ans. by NTA (1)

Sol. Since A, B, C, D are coplanner

Hence $\left[\overrightarrow{BA}\quad\overrightarrow{CA}\quad\overrightarrow{DA}\right]=0$

$$\begin{vmatrix}4&3&2\lambda-3\\7&5-\lambda&2\lambda-4\\6&0&2\lambda-6\end{vmatrix}=0$$

$\lambda=2,3$ Hence $\sum_{\lambda\in S}(\lambda+2)^2=41$

20. Let $A=\{x\in\mathbb{R}:[x+3]+[x+4]\le 3\}$,

$B=\left\{x\in\mathbb{R}:3^x\left(\sum_{r=1}^{\infty}\frac{3}{10^r}\right)^{x-3}<3^{-3x}\right\}$, where [t] denotes greatest integer function. Then,

(1) $A\cap B=\phi$

(2) $A=B$

(3) $B\subset C, A\ne B$

(4) $A\subset B, A\ne B$

Official Ans. by NTA (2)

Sol. $[x]+3+[x]+4\le 3$

$2[x]\le -4$

$[x]\le -2 \Rightarrow x\in(-\infty,-1)$ ……..(A)

$$3^x\left(\frac{3.\frac{1}{10}}{1-\frac{1}{10}}\right)^{x-3}<3^{-3x}$$

$27<3^{-3x}$

$-3x>+3$

$x<-1$ ……..(B)

$A=B$

SECTION-B

21. Let $a \in \mathbb{Z}$ and [t] be the greatest integer $\leq$ t. Then the number of points, where the function f(x) = [a + 13 sin x], x ∈ (0, π) is not differentiable, is ____

Official Ans. by NTA (25)

Sol. f(x) = [a + 13 sin x], x ∈ (0, π)

For [n sin x]; Total number of non differentiable points are = $2n-1$ for $x \in (0,\pi)$

So number of non differentiable points for [13 sin x] ⇒ 25 Points

22. A circle passing through the point $P(\alpha, \beta)$ in the first quadrant touches the two coordinate axes at the points A and B. The point P is above the line AB. The point Q on the line segment AB is the foot of perpendicular from P on AB. If PQ is equal to 11 units, then the value of $\alpha\beta$ is_____

Official Ans. by NTA (121)

Sol.

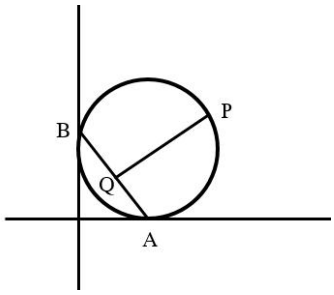

Let equation of circle is $(x-a)^2+(y-a)^2=a^2$

which is passing through P (α,β)

then $(\alpha-a)^2+(\beta-a)^2=a^2$

$\alpha^2+\beta^2-2\alpha a-2\beta a+a^2=0$

Here equation of AB is x + y = a

Let Q (α',β') be foot of perpendicular of P on AB

$$\frac{\alpha'-\alpha}{1}=\frac{\beta'-\beta}{1}=\frac{-(\alpha+\beta-a)}{2}$$

$$PQ^2=(\alpha'-\alpha)^2+(\beta'-\beta)=\frac{1}{4}(\alpha+\beta-a)^2+\frac{1}{4}(\alpha+\beta-\ )$$

$$121=\frac{1}{2}(\alpha+\beta-a)^2$$

$$242=\alpha^2+\beta^2-2\alpha a-2\beta a+a^2+2\alpha\beta$$

$$242=2\alpha\beta$$

$$\Rightarrow \alpha\beta=121$$

23. The number of ways of giving 20 distinct oranges to 3 children such that each child gets atleast one orange is_____

Official Ans. by NTA (171)

Sol. 20 distinct oranges distributed among 3 children so that each child gets at least one orange

$= 3^{20} - {}^3C_1\, 2^{20} + {}^3C_2\, 1^{20}$

Bonus

24. If the area of the region

$S=\{(x,y): 2y-y^2 \leq x^2 \leq 2y, x \geq y\}$ is equal to

$\frac{n+2}{n+1}-\frac{\pi}{n-1}$, then the natural number n is equal to

_____

Official Ans. by NTA (5)

Sol. $x^2+y^2-2y \geq 0$ & $x^2-2y \leq 0$, $x \geq y$

Hence required area = $\frac{1}{2}\times 2\times 2-\int_0^2 \frac{x^2}{2}dx-\left(\frac{\pi}{4}-\frac{1}{2}\right)$

$= \frac{7}{6}-\frac{\pi}{4} \Rightarrow n = 5$

25. Let the point (p, p + 1) lie inside the region

$E=\{(x,y): 3-x \leq y \leq \sqrt{9-x^2}, 0 \leq x \leq 3\}$ If the set of all values of p is the interval (a, b). then $b^2 + b - a^2$ is equal to _____

Official Ans. by NTA (3)

Sol. $3-x \le y \le \sqrt{9-x^2}$

Points (p, p + 1) lies on y = x + 1

So point of intersection between

y = x + 1 & y = 3 – x is x = 1, y = 2

and point of intersection between

$x+1=\sqrt{9-x^2}$ is $x=\frac{-1+\sqrt{17}}{2}$

Hence $p \in \left(1, \frac{-1+\sqrt{17}}{2}\right)$

Hence $b^2 + b - a^2 = 3$

26. Let y = y(x) be a solution of the differential equation (xcos x)dy + (xysinx + ycos x – 1)dx = 0, $0 < x < \frac{\pi}{2}$. If $\frac{\pi}{3}y\left(\frac{\pi}{3}\right)=\sqrt{3}$, then $\left|\frac{\pi}{6}y''\left(\frac{\pi}{6}\right)+2y'\left(\frac{\pi}{6}\right)\right|$ is equal to _____

Official Ans. by NTA (2)

Sol. (xcos x)dy + (xysinx + ycos x – 1)dx = 0, $0 < x < \frac{\pi}{2}$

$$\frac{dy}{dx}+\left(\frac{x\sin x+\cos x}{x\cos x}\right)y=\frac{1}{x\cos x}$$

IF = x secx

$$y.x\sec x=\int\frac{x\sec x}{x\cos x}dx=\tan x+c$$

Since $y\left(\frac{\pi}{3}\right)=\frac{3\sqrt{3}}{\pi}$

Hence $c=\sqrt{3}$

Hence $\left|\frac{\pi}{6}y''\left(\frac{\pi}{6}\right)+y'\left(\frac{\pi}{6}\right)\right|=|-2|=2$

27. The coefficient of x^{18} in the expansion of $\left(x^4-\frac{1}{x^3}\right)^{15}$ is _____

Official Ans. by NTA (5005)

Sol. $\left(x^4-\frac{1}{x^3}\right)^{15}$

$$T_{r+1}={}^{15}C_r\left(x^4\right)^{15-r}\left(\frac{-1}{x^3}\right)^r$$

60 –7r = 18

r = 6

Hence coeff. of $x^{18} = {}^{15}C_6 = 5005$

28. Let A={1, 2, 3, 4,.....10} and B = {0, 1, 2, 3, 4}. The number of elements in the relation R = {(a, b) ∈ A × A: $2(a-b)^2 + 3(a-b) \in B$} is_____

Official Ans. by NTA (18)

Sol. $A=\{1,2,3,.....10\}$

$B=\{0,1,2,3,4\}$

R = {(a, b) ∈ A × A: $2(a-b)^2 + 3(a-b) \in B$}

Now $2(a-b)^2+3(a-b)=(a-b)(2(a-b)+3)$

⇒ a = b or a– b = –2

When a = b ⇒ 10 order pairs

When a– b = –2 ⇒8 order pairs

Total = 18

29. Let the image of the point P(l, 2, 3) in the plane 2x – y + z = 9 be Q. If the coordinates of the point R are (6, 10, 7), then the square of the area of the triangle PQR is_

Official Ans. by NTA (594)

Sol. Let Q (α,β,γ) be the image of P, about the plane 2x – y + z = 9

$$\frac{\alpha-1}{2}=\frac{\beta-2}{-1}=\frac{\gamma-3}{1}=2$$

$\Rightarrow \alpha=5,\ \beta=0,\ \gamma=5$

Then area of triangle PQR is $=\frac{1}{2}\left|\overrightarrow{PQ}\times\overrightarrow{PR}\right|$

$=\left|-12\hat{i}-3\hat{j}+21\hat{k}\right| = \sqrt{144+9+441} = \sqrt{594}$

Square of area = 594

30. Let the tangent to the curve $x^2 + 2x - 4y + 9 = 0$ at the point P(1, 3) on it meet the y-axis at A. Let the line passing through P and parallel to the line $x - 3y = 6$ meet the parabola $y^2 = 4x$ at B. If B lies on the line $2x - 3y = 8$. then $(AB)^2$ is equal to

Official Ans. by NTA (292)

Sol. Equation of tangent at P (1, 3) to the curve

$x^2 + 2x - 4y + 9 = 0$ is $y - x = 2$

Then the point A is (0, 2)

Equation of line passing through P and parallel to the line $x - 3y = 6$.

The possible coordinate of B are (4, 4) or (16, 8)

But (4, 4) does not satisfy $2x - 3y = 8$

Thus the point B is (16, 8)

Then $(AB)^2 = 292$

SECTION-A

31. For the plane electromagnetic wave given by $E = E_0 \sin(\omega t - kx)$ and $B = B_0 \sin(\omega t - kx)$, the ratio of average electric energy density to average magnetic energy density is

(1) 1 (2) 1/2

(3) 2 (4) 4

Official Ans. by NTA (1)

Sol. $$\frac{\text{Electric energy density}}{\text{Magnetic energy density}} = \frac{\frac{1}{2}\epsilon_0 E_{rms}^2}{\left(\frac{B_{rms}^2}{2\mu_0}\right)}$$

$$= \left(\frac{E_{rms}}{B_{rms}}\right)^2 . \mu_0 \epsilon_0 \qquad \left[C = \frac{1}{\mu_0 \epsilon_0}\right]$$

$$= \frac{C^2}{C^2} = 1$$

32.

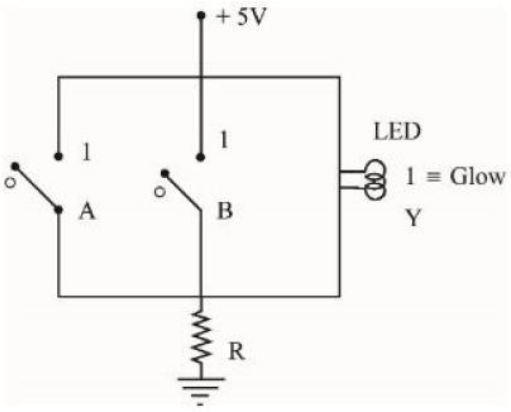

Name the logic gate equivalent to the diagram attached

(1) OR (2) NOR

(3) NAND (4) AND

Official Ans. by NTA (2)

Sol. Circuit is closed when neither A nor B is closed ⇒ current flows for A = 0 B = 0 when either or both of A & B is closed we get current bypass from switch

Hence it is "NOR" gate

33. A small ball of mass M and density ρ is dropped in a viscous liquid of density ρ_0. After some time, the ball falls with a constant velocity. What is the viscous force on the ball ?

(1) $F = Mg\left(1 - \frac{\rho_0}{\rho}\right)$ (2) $F = Mg\left(1 + \frac{\rho}{\rho_0}\right)$

(3) $F = Mg\left(1 + \frac{\rho_0}{\rho}\right)$ (4) $F = Mg(1 \pm \rho\rho_0)$

Official Ans. by NTA (1)

Sol.

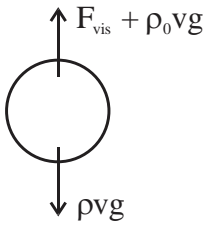

For constant velocity $F_{net} = 0$

$F_{vis} + \rho_0 vg = \rho vg$

$F_{vis} = (\rho - \rho_0)\, vg$

$$= \rho vg\left(1 - \frac{\rho_0}{\rho}\right)$$

$$= Mg\left(1 - \frac{\rho_0}{\rho}\right)$$

34. The number of air molecules per cm^3 increased from 3×10^{19} to 12×10^{19}. The ratio of collision frequency of air molecules before and after the increase in number respectively is

(1) 1.25 (2) 0.25

(3) 0.75 (4) 0.50

Official Ans. by NTA (2)

Sol. Collision frequency,

$$f = \frac{V}{\lambda} = \frac{V}{\left(\frac{1}{\sqrt{2}\pi d^2 n_v}\right)} = \sqrt{2}\pi d^2 v n_v$$

$\therefore$ $f \propto n_v$, n_v is number density

$$\frac{f_1}{f_2} = \frac{n_{v_1}}{n_{v_2}} = \frac{3 \times 10^{19}}{12 \times 10^{-19}} = 0.25$$

35. A source supplies heat to a system at the rate of 1000 W. If the system performs work at a rate of 200 W. The rate at which internal energy of the system increases

(1) 1200 W (2) 600 W
(3) 500 W (4) 800 W

Official Ans. by NTA (4)

Sol. dQ = dU + dw

$$\frac{dU}{dt} = \frac{dQ}{dt} - \frac{dw}{dt}$$

$$\frac{dU}{dt} = 1000 - 200 = 800 \text{ W}$$

36. A particle is moving with constant speed in a circular path. When the particle turns by an angle 90°, the ratio of instantaneous velocity to its average velocity is $\pi : x\sqrt{2}$. The value of x will be

(1) 2 (2) 5
(3) 1 (4) 7

Official Ans. by NTA (1)

Sol.

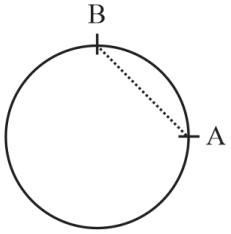

AB = R$\sqrt{2}$

Let instantaneous velocity be v. time,

$$t = \frac{\text{Arc length}}{v} = \frac{2\pi\frac{R}{4}}{v} = \frac{\pi R}{2v}$$

average velocity,

$$< v > = \frac{AB}{t} = \frac{R\sqrt{2}(2v)}{\pi R} = \frac{2\sqrt{2}v}{\pi}$$

$$\Rightarrow \frac{V}{< V >} = \frac{\pi}{2\sqrt{2}}.$$

37. A small block of mass 100 g is tied to a spring of spring constant 7.5 N/m and length 20 cm. The other end of spring is fixed at a particular point A. If the block moves in a circular path on a smooth horizontal surface with constant angular velocity 5 rad/s about point A, then tension in the spring is

(1) 1.5 N (2) 0.75 N
(3) 0.25 N (4) 0.50 N

Official Ans. by NTA (2)

Sol.

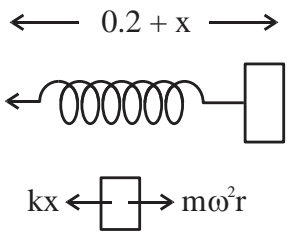

Let extension in length of spring be x.

Radius of circle r = 0.2 + x

$Kx = m\omega^2 r$

$$7.5x = \left(\frac{1}{10}\right)\left(5^2\right)(0.2 + x)$$

$$\Rightarrow \frac{15}{2}x = \frac{5}{2}\left(x + \frac{1}{5}\right)$$

$$\Rightarrow x = \frac{1}{10}$$

$$\therefore \text{ Tension in spring } = kx = 7.5 \times \frac{1}{10} = 0.75\text{N}$$

38. A monochromatic light wave with wavelength λ_1 and frequency ν_1 in air enters another medium. If the angle of incidence and angle of refraction at the interface are 45° and 30° respectively, then the wavelength λ_2 and frequency ν_2 of the refracted wave are :

(1) $\lambda_2 = \lambda_1, \nu_2 = \sqrt{2}\nu_1$ (2) $\lambda_2 = \frac{1}{\sqrt{2}}\lambda_1, \nu_2 = \nu_1$

(3) $\lambda_2 = \sqrt{2}\lambda_1, \nu_2 = \nu_1$ (4) $\lambda_2 = \lambda_1, \nu_2 = \frac{1}{\sqrt{2}}\nu_1$

Official Ans. by NTA (2)

Sol.

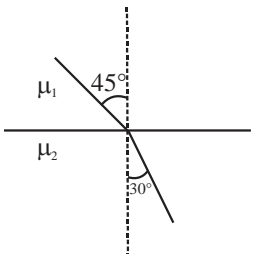

Snell's law $\mu_1 \sin 45° = \mu_2 \sin 30°$

$$\frac{\mu_1}{\mu_2} = \frac{1}{\sqrt{2}}$$

$$\Rightarrow \frac{\mu_1}{\mu_2} = \frac{\lambda_2}{\lambda_1} = \frac{1}{\sqrt{2}}$$

$$\Rightarrow \lambda_2 = \frac{\lambda_1}{\sqrt{2}}$$

Frequency doesn't change on change in medium.

39. Given below are two statements : one is labelled as **Assertion A** and the other is labelled as **Reason R.**

Assertion A : When a body is projected at an angle 45°, it's range is maximum.

Reason R : For maximum range, the value of sin2θ should be equal to one.

In the light of the above statements, choose the **correct** answer from the options given below :

(1) Both **A** and **R** are correct but **R** is **NOT** the correct explanation of **A**

(2) Both **A** and **R** are correct **R** is the correct explanation of **A**

(3) **A** is true but **R** is false

(4) **A** is false but **R** is true

Official Ans. by NTA (2)

Sol. $R = \frac{u^2}{g}\sin 2\theta$

R is maximum for 2θ = 90°.

40. Two resistances are given as $R_1 = (10 \pm 0.5)\Omega$ and $R_2 = (15 \pm 0.5)\Omega$. The percentage error in the measurement of equivalent resistance when they are connected in parallel is

(1) 6.33 (2) 2.33

(3) 4.33 (4) 5.33

Official Ans. by NTA (3)

Sol. $\frac{1}{R} = \frac{1}{R_1} + \frac{1}{R_2}$

Differentiating both sides, we get

$$\frac{\Delta R}{R^2} = \frac{\Delta R_1}{R_1^2} + \frac{\Delta R_2}{R_2^2} \left[R = \frac{R_1 R_2}{R_1 + R_2} = \frac{10 \times 15}{10 + 15} = 6 \right]$$

$$\Rightarrow \frac{\Delta R}{R} = \left(\frac{\Delta R_1}{R_1^2} + \frac{\Delta R_2}{R_2^2} \right) R$$

$$= \left(\frac{0.5}{100} + \frac{0.5}{225} \right) 6$$

$$= \left(\frac{6 \times 0.5}{25} \right) \left(\frac{1}{4} + \frac{1}{9} \right) = \frac{13}{300}$$

$$\frac{\Delta R}{R} \times 100 = \frac{13}{3} = 4.33\%$$

41. A planet has double the mass of the earth. Its average density is equal to the that of the earth. An object weighing W on earth will weigh on that planet :

(1) $2^{2/3}$ W

(2) W

(3) $2^{1/3}$ W

(4) 2 W

Official Ans. by NTA (3)

Sol. $m = \rho \times \frac{4}{3}\pi R^3$

$R \propto m^{\frac{1}{3}} (\rho = \text{constant})$

$\text{weight} = W \propto g \propto \frac{Gm}{R^2}$

$W \propto \frac{m}{m^{2/3}} \propto m^{1/3}$

So, $W^1 = (2)^{1/3} W$

42. Given below are two statements : one is labelled as **Assertion A** and the other is labelled as **Reason R.**

Assertion A : Earth has atmosphere whereas moon doesn't have any atmosphere.

Reason R : The escape velocity on moon is very small as compared to that on earth.

In the light of the above statement, choose the correct answer from the options given below :

(1) A is true but R is false

(2) A is false but R is true

(3) Both A and R are correct but R is NOT the correct explanation of A

(4) Both A and R are correct and R is correct explanation of A

Official Ans. by NTA (4)

Sol. At Moon, due to low escape velocity, the rms velocity of molecules is greater than escape velocity. Hence molecules escape and there is no atmosphere at Moon.

43.

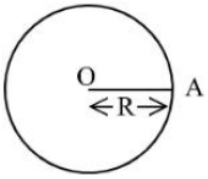

For a uniformly charged thin spherical shell, the electric potential (V) radially away from the center (O) of shell can be graphically represented as

(1)
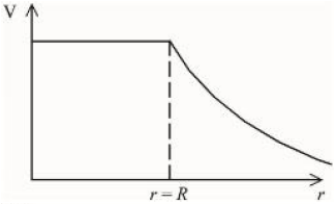

(2)
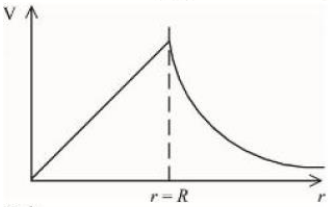

(3)
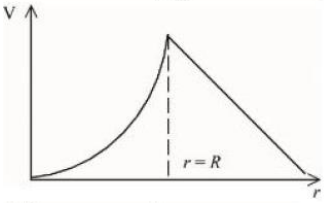

(4)
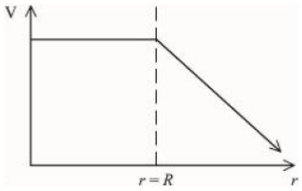

Official Ans. by NTA (1)

Sol.

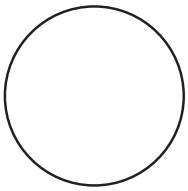

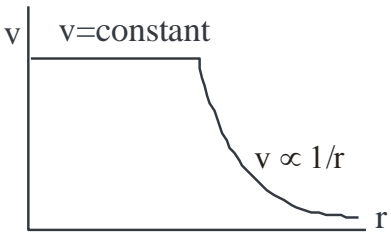

$$V_{inside} = \frac{kQ}{R}$$

$$V_{outside} = \frac{kQ}{r}$$

44. The resistivity (ρ) of semiconductor varies with temperature. Which of the following curve represents the correct behaviour

(1)
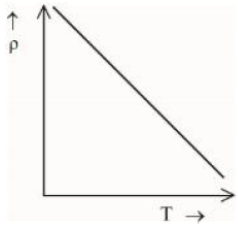

(2)
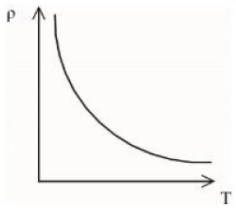

(3)
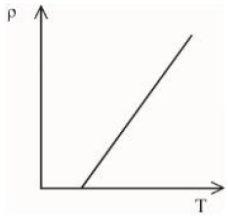

(4)
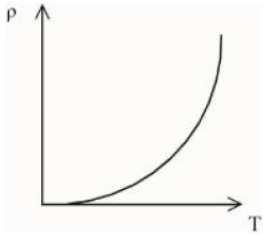

Official Ans. by NTA (2)

Sol.

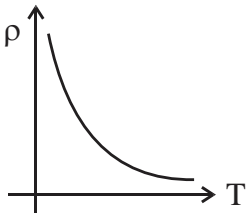

$$\rho = \frac{m}{ne^2\tau}$$

With rise in temperature, number density (n) of electrons and holes increases for semiconductors.

As m, e, τ are constant

$$\rho \propto \frac{1}{n} \Rightarrow \rho \propto \frac{1}{T} \text{ [Rectangular hyperbola]}$$

45. The kinetic energy of an electron, α-particle and a proton are given as 4K, 2K and K respectively. The de-Broglie wavelength associated with electron (λe) α-particle ($\lambda\alpha$) and the proton (λp) are as follows :

(1) $\lambda\alpha = \lambda p < \lambda e$

(2) $\lambda\alpha > \lambda p > \lambda e$

(3) $\lambda\alpha < \lambda p < \lambda e$

(4) $\lambda\alpha = \lambda p > \lambda e$

Official Ans. by NTA (3)

Sol.

	Electron	Alpha	Proton
Mass :	$\frac{m}{1840}$	4m	m
Charge :	e	2e	e
Kinetic : energy	4K	2K	K
$\lambda = \frac{h}{\sqrt{2mK}}$	$\frac{h}{\sqrt{2.\frac{m}{1840}.4K}}$	$\frac{h}{\sqrt{2.4m.2K}}$	$\frac{h}{\sqrt{2mK}}$

$\lambda_\alpha < \lambda_p < \lambda_e$

46. By what percentage will the transmission range of a TV tower be affected when the height of the tower is increased by 21% ?

(1) 14% (2) 12%

(3) 10% (4) 15%

Official Ans. by NTA (3)

Sol. Range, $R = \sqrt{2Rh}$

$R_1 = \sqrt{2Rh_1}$

$h_2 = h_1 + \left(h_1 \times \frac{21}{100}\right) = 1.21h_1$

$\therefore \quad R_2 = \sqrt{2Rh_2} = \sqrt{2R(1.21)h_1} = 1.1\sqrt{2Rh_1}$

$\therefore \quad R_2 = 1.1\ R_1$

% increase in range

$= \frac{R_2 - R_1}{R_1} \times 100 = \left(\frac{R_2}{R_1} - 1\right) \times 100$

$= (1.1 - 1) \times 100 = 10\%$

47.

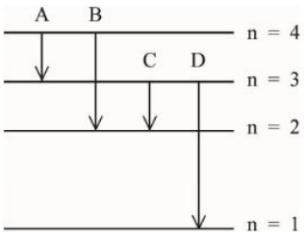

The energy levels of an hydrogen atom are shown below. The transition corresponding to emission of shortest wavelength is

(1) C (2) D

(3) B (4) A

Official Ans. by NTA (2)

Sol. $\Delta E = \frac{hc}{\lambda} \Rightarrow \lambda \alpha \frac{1}{\Delta E}$

For shortest wavelength, energy gap should be maximum.

So, correct choice is transition from n = 3 to n = 1.

48.

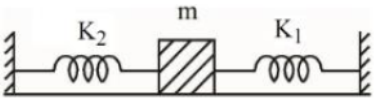

A mass m is attached to two springs as shown in figure. The spring constants of two springs are K_1 and K_2. For the frictionless surface, the time period of oscillation of mass m is

(1) $\frac{1}{2\pi}\sqrt{\frac{K_1 + K_2}{m}}$

(2) $\frac{1}{2\pi}\sqrt{\frac{K_1 - K_2}{m}}$

(3) $2\pi\sqrt{\frac{m}{K_1 + K_2}}$

(4) $2\pi\sqrt{\frac{m}{K_1 - K_2}}$

Official Ans. by NTA (3)

Sol.

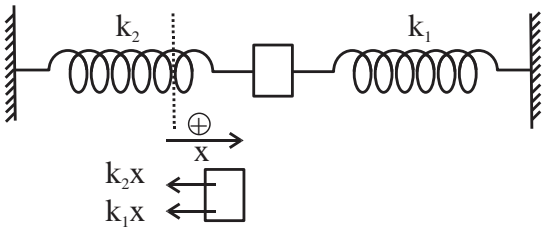

On displacing m to right by x

$F = -(k_1x + k_2x) = -(k_1 + k_2)x$

$a = \frac{F}{m} = -\left(\frac{k_1 + k_2}{m}\right)x = -\omega^2 x$

$\therefore \quad \omega = \sqrt{\frac{k_1 + k_2}{m}} \Rightarrow T = \frac{2\pi}{\omega} = 2\pi\sqrt{\frac{m}{k_1 + k_2}}$

49. The induced emf can be produced in a coil by

A. moving the coil with uniform speed inside magnetic field

B. moving the coil with non-uniform speed inside uniform magnetic field

C. rotating the coil inside the uniform magnetic field

D. changing the area of the coil inside the uniform magnetic field

Choose the correct answer from the options given below:

(1) B and D only (2) B and C only

(3) A and C only (4) C and D only

Official Ans. by NTA (4)

Sol.

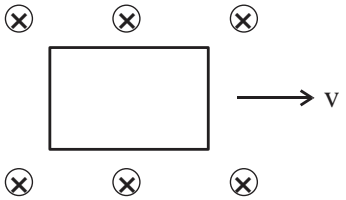

Moving a coil inside a uniform magnetic field either with uniform or non-uniform speed doesn't changes flux, so, no emf is induced.

50. A long straight wire of circular cross-section (radius a) is carrying steady current I. The current I is uniformly distributed across this cross-section. The magnetic field is

(1) Zero in the region r < a and inversely proportional to r in the region r > a

(2) Inversely proportional to r in the region r < a and uniform throughout in the region r > a

(3) Directly proportional to r in the region r < a and inversely proportional to r in the region r > a

(4) Uniform in the region r < a and inversely proportional to distance r from the axis, in the region r > a

Official Ans. by NTA (3)

Sol. $$B = \begin{cases} \dfrac{\mu_0 I r}{\pi a^2} & r \le a \\ \dfrac{\mu_0 I}{\pi r^2} & r \ge a \end{cases}$$

SECTION-B

51. A pole is vertically submerged in swimming pool, such that it gives a length of shadow 2.15 m within water when sunlight is incident at an angle of 30° with the surface of water. If swimming pool is filled to a height of 1.5 m, then the height of the pole above the water surface in centimetres is ($n_w = 4/3$) _____ .

Official Ans. by NTA (50)

Sol.

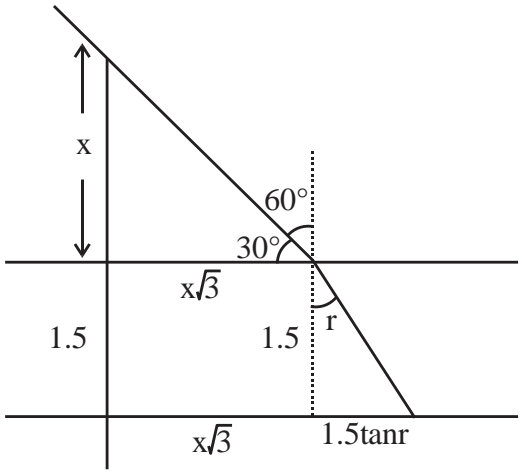

By Snell's law

$$1\sin 60° = \frac{4}{3}\sin r \rightarrow \sin r = \frac{3\sqrt{3}}{8} \rightarrow \tan r = \frac{3\sqrt{3}}{\sqrt{37}}$$

By the diagram

$$x\sqrt{3} + 1.5\tan r = 2.15$$

$$x\sqrt{3} = 2.15 - 1.5 \times \frac{3\sqrt{3}}{\sqrt{37}}$$

$$x = \frac{2.15}{\sqrt{3}} - \frac{1.5 \times 3}{\sqrt{37}}$$

$= 1.241 - 0.739$

$= 0.502$

≈ 0.50 meter

x = 50 cm

52. The length of a metallic wire is increased by 20% and its area of cross section is reduced by 4%. The percentage change in resistance of the metallic wire is _____ .

Official Ans. by NTA (25)

Sol. $R = \rho\dfrac{\ell}{A}$ be the initial resistance new resistance

$$R' = \rho\frac{1.2\ell}{0.96A} = 1.25\rho\frac{\ell}{A} = 1.25R$$

$$\text{percentage change} = \frac{1.25R - R}{R} \times 100 = 25\%$$

53. A particle of mass 10 g moves in a straight line with retardation 2x, where x is the displacement in SI units. Its loss of kinetic energy for above displacement is $\left(\frac{10}{x}\right)^{-n}$ J. The value of n will be _____ .

Official Ans. by NTA (2)

Sol. Loss of K.E = work done against retarding force.

$$= \int_0^x madx = \int_0^x m2xdx = mx^2$$

$$= (10^{-2}\text{kg})x^2\text{J} = \left(\frac{10}{x}\right)^{-2}\text{J}$$

So n = 2

54.

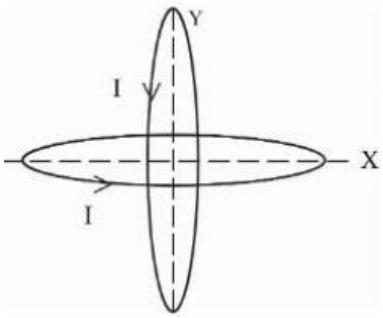

Two identical circular wires of radius 20 cm and carrying current $\sqrt{2}$ A are placed in perpendicular planes as shown in figure. The net magnetic field at the centre of the circular wire is _____ × 10^{-8} T. (Take π = 3.14)

Official Ans. by NTA (628)

Sol. Magnetic field B_C at center $= \frac{\mu_0 i}{2r}$

$$= \frac{4\pi\times10^{-7}}{2\times0.2}\times\sqrt{2}\text{T}$$

Net magnetic field is

$$B_C\sqrt{2} = \frac{4\pi\times10^{-7}\times\sqrt{2}}{2\times0.2}\times\sqrt{2}\text{T} = 2\pi\times10^{-6}\text{T}$$

$$= 200\pi\times10^{-8}\text{T}$$

$$= 2\times314\times10^{-8}\text{T}$$

$$= 628\times10^{-8}\text{T}$$

55. A person driving car at a constant speed of 15 m/s is approaching a vertical wall. The person notices a change of 40 Hz in the frequency of his car's horn upon reflection from the wall. The frequency of horn is _____ Hz.

(Given : Speed of sound : 330 m/s)

Official Ans. by NTA (420)

Sol. Frequency of reflected sound $= \left(\frac{v+v_c}{v-v_c}\right)f_0$

$$f = \left(\frac{330+15}{330-15}\right)\times f_0$$

$$= \frac{345}{315}f_0$$

$$\frac{345}{315}f_0 - f_0 = 40$$

$$\frac{30}{315}f_0 = 40$$

$$f_0 = \frac{4\times315}{3} = 420\text{Hz}$$

56. The radius of fifth orbit of the Li^{++} is _____ × 10^{-12} m. Take : radius of hydrogen atom = 0.51Å

Official Ans. by NTA (425)

Sol. $r_n = r_0\frac{n^2}{z} \rightarrow r_n = 0.51\times\frac{25}{3}\text{Å} = 4.25\times10^{-10}\text{m}$

= 425 × 10^{-12} m

57. A steel rod has a radius of 20 mm and a length of 2.0 m. A force of 62.8 kN stretches it along its length. Young's modulus of steel is 2.0 × 10^{11} N/m^2. The longitudinal strain produced in the wire is _____ × 10^{-5}

Official Ans. by NTA (25)

Sol. Strain $= \frac{\text{stress}}{Y} = \frac{\frac{62.8\times10^3}{\pi\times(0.02)^2}}{2\times10^{11}}$

$= \frac{62.8\times10^3}{3.14\times4\times10^{-4}\times2\times10^{11}}$

$= 2.5 \times 10^{-4}$

$= 25 \times 10^{-5}$

58. An ideal transformer with purely resistive load operates at 12 kV on the primary side. It supplies electrical energy to a number of nearby houses at 120 V. The average rate of energy consumption in the houses served by the transformer is 60 kW. The value of resistive load (Rs) required in the secondary circuit will be _____ mΩ.

Official Ans. by NTA (240)

Sol. $v_p = 12 \times 10^3$ volts

$v_s = 120$ volts

$p_s = 60$ KW $= v_s \times i_s$

$i_s = \frac{60\times10^3}{120} = 5\times10^2 A$

$R_L = \frac{v_s}{i_s} = \frac{120}{5\times10^2} = 24\times10^{-2} = 240\times10^{-3}\Omega$

$= 240$ mΩ

59. Two identical solid spheres each of mass 2 kg and radii 10 cm are fixed at the ends of a light rod. The separation between the centres of the spheres is 40 cm. The moment of inertia of the system about an axis perpendicular to the rod passing through its middle point is _____ $\times 10^{-3}$ kg-m^2

Official Ans. by NTA (176)

Sol.

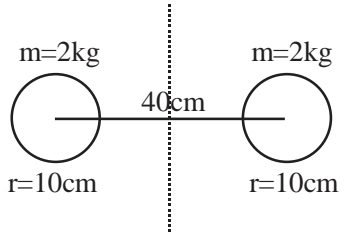

$I = 2\left(I_{cm} + md^2\right)$

$= 2\left(\frac{2}{5}mr^2 + md^2\right)$

$= \frac{4}{5}\times2\times(0.1)^2 + 2(2)(0.20)^2$

$= \frac{8}{5}\times10^{-2} + 16\times10^{-2}$

$= (1.6+16)\times10^{-2}$

$= 17.6\times10^{-2}$

$I = 176\times10^{-3}$ kg m^2

60.

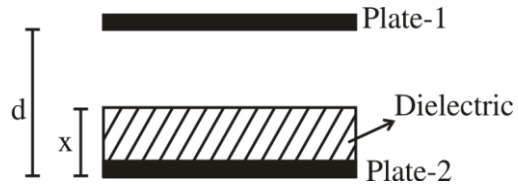

A parallel plate capacitor with plate area A and plate separation d is filled with a dielectric material of dielectric constant K = 4. The thickness of the dielectric material is x, where x < d.

Let C_1 and C_2 be the capacitance of the system for $x = \frac{1}{3}d$ and $x = \frac{2d}{3}$, respectively. If $C_1 = 2\mu F$ the value of C_2 is _____ μF

Official Ans. by NTA (3)

Sol. For $x = \frac{d}{3}$

$C_1 = \frac{\epsilon_0 A}{\left(\frac{d/3}{k} + \frac{2d}{3}\right)} = \frac{\epsilon_0 A}{\frac{d}{12} + \frac{2d}{3}}$

$= \frac{\epsilon_0 A}{d}\times\left(\frac{12}{9}\right)$

$C_1 = \frac{4}{3}\frac{\epsilon_0 A}{d} = 2\mu F$

for $x = \frac{2d}{3}$

$C_2 = \frac{\epsilon_0 A}{\left(\frac{2d/3}{k} + \frac{d}{3}\right)} = \frac{\epsilon_0 A}{d}\times2$

$\Rightarrow \frac{6}{4}\times2 = 3\mu F$

SECTION-A

61. A compound is formed by two elements X and Y. The element Y forms cubic close packed arrangement and those of element X occupy one third of the tetrahedral voids. What is the formula of the compound?

(1) X_2Y_3

(2) X_3Y

(3) X_3Y_2

(4) XY_3

Official Ans. by NTA (1)

Sol. Y : CCP $\Rightarrow$ 4Y

X = 1/3 THV = 1/3 × 8 $\Rightarrow$ 8/3x

$\therefore$ Formula : $X_{8/3}Y_4$ or X_2Y_3

62. **Match List I with List II**

List I Element detected		List II Reagent used/ Product formed	
A	Nitrogen	I.	$Na_2[Fe(CN)_5 NO]$
B	Sulphur	II.	$AgNO_3$
C	Phosphorous	III.	$Fe_4[Fe(CN)_6]_3$
D	Halogen	IV.	$(NH_4)_2 MoO_4$

Choose the correct answer from the options given below:

(1) A-II, B-IV, C-I, D-III

(2) A-IV, B-II, C-I, D-III

(3) A-II, B-I, C-IV, D-III

(4) A-III, B-I, C-IV, D-II

Official Ans. by NTA (4)

Nitrogen detection by lassaigne's method

$Na + C + N \rightarrow NaCN$

$6NaCN + FeSO_4 \rightarrow Na_4[Fe(CN)_6] + Na_2SO_4$

$Na_4[Fe(CN)_6] + Fe^{3+} \rightarrow Fe_4[Fe(CN)_6]_3$

(Prussian blue)

Sulphur detection by Sodium nitroprusside

$Na_2[Fe(CN)_5 NO] + Na_2S \rightarrow Na_4[Fe(CN)_5 NOS]$

[Purple]

Phosphorus detection by ammonium molybdate

$Na_3PO_4 + 3HNO_3 \rightarrow H_3PO_4 + 3NaNO_3$

$H_3PO_4 + 12(NH_4)_2 MoO_4 + 21HNO_3 \rightarrow$

$(NH_4)_3 PO_4.\ 12MoO_3 + 21NH_4NO_3 + 12H_2O$

(canary yellow)

Halogen give specific coloured ppt with $AgNO_3(aq)$

$NaCl + AgNO_3(aq) \rightarrow AgCl + NaNO_3$

(White)

$NaBr + AgNO_3(aq) \rightarrow AgBr + NaNO_3$

(Pale yellow)

$NaI + AgNO_3(aq) \rightarrow AgI + NaNO_3$

(Yellow)

63. The standard electrode potential of M^+/M in aqueous solution does not depend on

(1) Ionisation of a solid metal atom

(2) Sublimation of a solid metal

(3) Ionisation of a gaseous metal atom

(4) Hydration of a gaseous metal ion

Official Ans. by NTA (1)

Sol. Factual

64. Polymer used in orlon is:

(1) Polyacrylonitrile

(2) Polyethene

(3) Polycarbonate

(4) Polyamide

Official Ans. by NTA (1)

Sol.

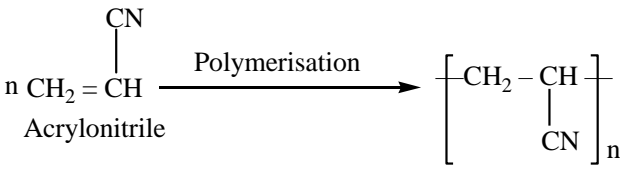

Acrylonitrile

Polyacrylonitrile (Orlon)

65. The difference between electron gain enthalpies will be maximum between:

(1) Ne and F

(2) Ne and Cl

(3) Ar and Cl

(4) Ar and F

Official Ans. by NTA (2)

Sol. Cl has the most negative ΔH_{eg} among all the elements and Ne has the most positive ΔH_{eg}.

66. Match List I with List II

	List I Enzymatic reaction		List II Enzyme
A	Sucrose → Glucose and Fructose	I.	Zymase
B	Glucose→ethyl alcohol and CO_2	II.	Pepsin
C	Starch → Maltose	III.	Invertase
D	Proteins → Amino acids	IV.	Diastase

Choose the correct answer from the options given below:

(1) A-III, B-I, C-II, D-IV

(2) A-I, B-IV, C-III, D-II

(3) A-III, B-I, C-IV, D-II

(4) A-I, B-II, C-IV, D-III

Official Ans. by NTA (3)

Sol. Factual

67. The possibility of photochemical smog formation is more at

(1) The places with healthy vegetation

(2) Himalayan villages in winter

(3) Marshy lands

(4) Industrial areas

Official Ans. by NTA (4)

Sol. Photochemical smog occurs in warm, dry and sunny climate. The main components come from the action of sunlight on unsaturated hydrocarbon and nitrogen oxides produced by automobiles and factories.

68. The setting time of Cement is increased by adding

(1) Clay

(2) Silica

(3) Limestone

(4) Gypsum

Official Ans. by NTA (4)

Sol. Factual

69. Given below are two statements: one is labelled as assertion and the other is labelled as reason .

Assertion: Loss of electron from hydrogen atom results in nucles of ~1.5×10^{-3} pm size.

Reason: Proton (H^+) always exists in combined form

In the light of the above statements, choose the most appropriate answer from the options given below:

(1) Both A and R are correct and R is the correct explanation of A

(2) A is correct but R is not correct

(3) A is not correct but R is correct

(4) Both A and R are correct but R is NOT the correct explanation of A.

Official Ans. by NTA (4)

Sol. Factual

70.

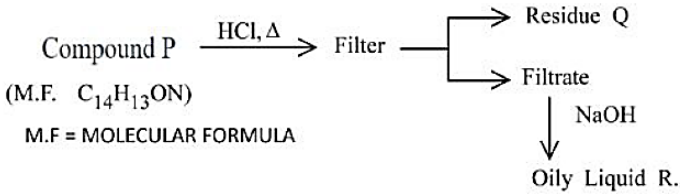

Compound P is neutral. Q gives effervescence with $NaHCO_3$ while R reacts with Hinsbergs reagent to give solid soluble in NaOH. Compound P is

(1) 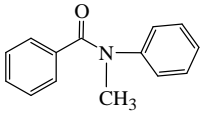

(2) 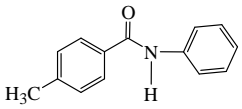

(3) 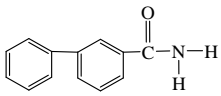

(4) 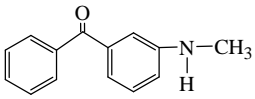

Official Ans. by NTA (2)

Sol.

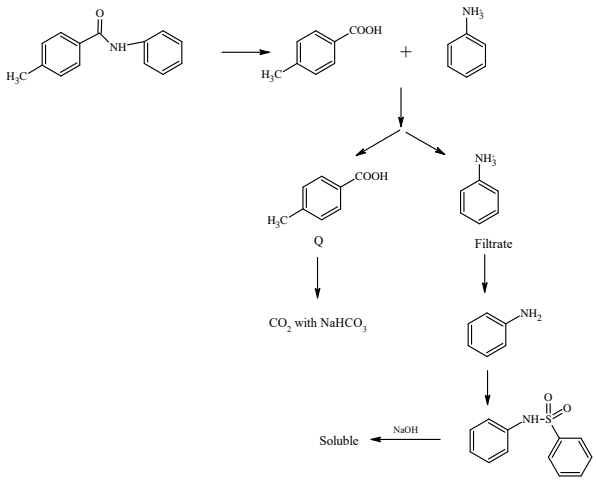

71. Match List I with List II

	List I Name of reaction		List II Reagent used
A	Hell-Volhard-Zelinsky reaction	I.	$NaOH + I_2$
B	Iodoform reaction	II.	(i) CrO_2Cl_2,CS_2(ii) H_2O
C	Etard reaction	III.	(i) Br_2/red phosphorus (ii) H_2O
D	Gatterman-Koch reaction	IV.	CO, HCl, anhyd. $A1C1_3$

Choose the correct answer from the options given below:

(1) A-III, B-II, C-I, D-IV
(2) A-III, B-I, C-IV, D-II
(3) A-I, B-II, C-III, D-IV
(4) A-III, B-I, C-II, D-IV

Official Ans. by NTA (4)

Sol. HVZ reactions = Br_2 / red P
Iodoform reaction = $NaOH + I_2$
Etard reaction = (i) CrO_2 Cl_2, CS_2(ii) H_2O
Gatterman-Koch Reaction = CO, HCl, Anhydrous, $AlCl_3$

72.

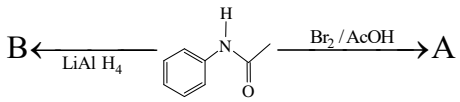

The major products A and B from the following reactions are:

(1) A = 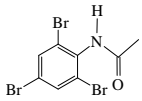 , B = 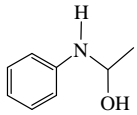

(2) A = 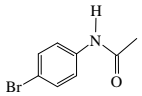 , B = 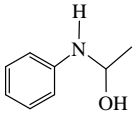

(3) A = 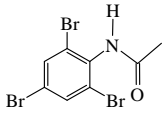 , B = 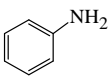

(4) A = 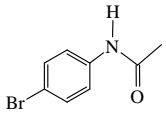 , B = 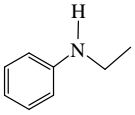

Official Ans. by NTA (4)

Sol.

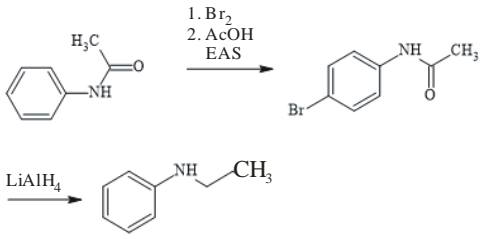

73. Given below are two statements, one is labelled as **Assertion A** and the other is labelled as **Reason R.**

Assertion A: The spin only magnetic moment value for $[Fe(CN)_6]^{3-}$ is 1.74 BM, whereas for $[Fe(H_2O)_6]^{3+}$ is 5.92 BM.

Reason R : In both complexes, Fe is present in +3 oxidation state.

In the light of the above statements, choose the correct answer from the options given below:

(1) Both A and R are true but R is NOT the correct explanation of A
(2) A is false but R is true
(3) A is true but R is false
(4) Both A and R are true and R is the correct explanation of A

Official Ans. by NTA (1)

Sol. $[Fe(CN)_6]^{3-}$

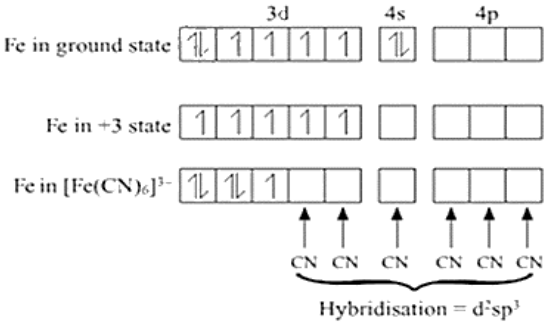

Unpaired electron = 1

$\mu = \sqrt{n(n+2)} = \sqrt{1\times 3} = 1.74$ B.M.

$[Fe(H_2O)_6]^{3+}$ No pairing because H_2O is WFL

Number of unpaired electrons = 5, μ = 5.92 BM

Assertion is true, Reason is true but not correct explanation.

74. Match List I with List II

	List I Vitamin		List II Deficiency disease
A	Vitamin A	I.	Beri-Beri
B	Thiamine	II.	Cheilosis
C	Ascorbic acid	III.	Xeropthalmia
D	Riboflavin	IV.	Scurvy

Choose the correct answer from the options given below:

(1) A-IV, B-II,C-III, D-I (2) A-III, B-II, C-IV, D-I
(3) A-IV, B-I,C-III, D-II (4) A-III,B-I,C-IV, D-II

Official Ans. by NTA (4)

Sol. Factual

75. Which of the following options are correct for the reaction

$2[Au(CN)_2]^-_{(aq)} + Zn(s) \rightarrow 2Au(s) + [Zn(CN)_4]^{2-}_{(aq)}$

A. Redox reaction

B. Displacement reaction

C. Decomposition reaction

D. Combination reaction

Choose the correct answer from the options given below:

(1) A and B only (2) A only

(3) C and D only (4) A and D only

Official Ans. by NTA (1)

Sol. $2\left[\overset{+1}{Au}(CN)_2\right]^- + \overset{0}{Z}n(s) \longrightarrow 2\overset{0}{Au} + \left[\overset{+2}{Zn}(CN)_4\right]^{-2}$

Zn displaced Au^+

Reduction and Oxidation both are taking place.

76. **Match List I with List II**

List I Oxide		List II Type of Bond	
A	N_2O_4	I.	1N = O bond
B	NO_2	II.	1N – O – N bond
C	N_2O_5	III.	1N – N bond
D	N_2O	IV.	1N = N / N ≡ N bond

Choose the correct answer from the options given below:

(1) A-II, B-IV, C-III, D-I

(2) A-II, B-I, C-III, D-IV

(3) A-III, B-I, C-IV, D-II

(4) A-III, B-I, C-II, D-IV

Official Ans. by NTA (4)

Sol. N_2O_4

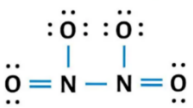

NO_2

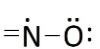

N_2O_5

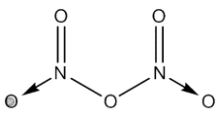

N_2O

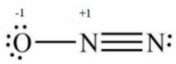 and 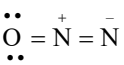

77. Strong reducing and oxidizing agents among the following, respectively, are

(1) Ce^{4+} and Eu^{2+} (2) Ce^{4+} and Tb^{4+}

(3) Ce^{3+} and Ce^{4+} (4) Eu^{2+} and Ce^{4+}

Official Ans. by NTA (4)

Sol. **Factual**

78.

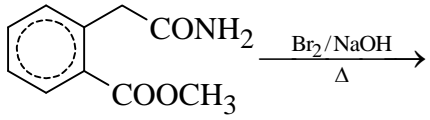

The major product formed in the following reaction is

(1) 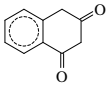 (2) 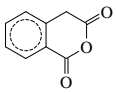

(3) 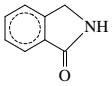 (4) 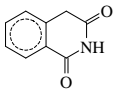

Official Ans. by NTA (3)

Sol. 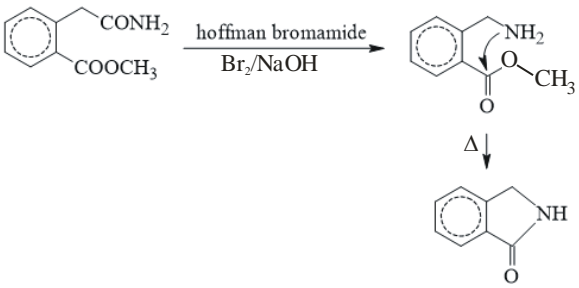

79. For a concentrated solution of a weak electrolyte (K_{eq}= equilibrium constant) A_2B_3 of concentration 'c', the degree of dissociation "α' is

(1) $\left(\frac{K_{eq}}{108c^4}\right)^{\frac{1}{5}}$ (2) $\left(\frac{K_{eq}}{6c^5}\right)^{\frac{1}{5}}$

(3) $\left(\frac{K_{eq}}{5c^4}\right)^{\frac{1}{5}}$ (4) $\left(\frac{K_{eq}}{25c^2}\right)^{\frac{1}{5}}$

Official Ans. by NTA (1)

Sol. $A_2B_3(aq.) \rightleftharpoons 2A^{3+}_{(aq.)} + 3B^{2-}_{(aq)}$

$c(1-\alpha)$ $2c\alpha$ $3c\alpha$

$$K_{eq} = \frac{\left[A^{3+}\right]^2\left[B^{2-}\right]^3}{\left[A_2B_3\right]} = \frac{4c^2\alpha^2 \times 27c^3\alpha^3}{c(1-\alpha)}$$

$$K_{eq} == \frac{108c^5\alpha^5}{c} \quad \alpha = \left(\frac{K_{eq}}{108c^4}\right)^{\frac{1}{5}}$$

80. For the reaction:

$$RCH_2Br + I^- \xrightarrow{\text{Acetone}} \underset{\text{major}}{RCH_2I} + Br^-$$

The correct statement is :

(1) The transition state formed in the above reaction is less polar than the localised anion.

(2) The reaction can occur in acetic acid also.

(3) The solvent used in the reaction solvates the ions formed in rate determining step.

(4) Br^- can act as competing nucleophile.

Official Ans. by NTA (1)

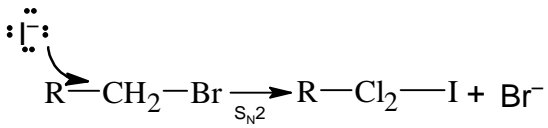

Sol. This is finkelstein reaction

Transition state 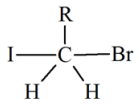

Clearly, the transition state is less polar than free anions. $Br^-$and I^-

Acetic acid is protic which does not support S_N2

Acetone does not solvate anion

Br^- gets precipitated and hence can not compete with I^-

So only (1)is correct

SECTION-B

81. The wavelength of an electron of kinetic energy 4.50×10^{-29}J is…… $\times 10^{-5}$ m. (Nearest integer)

Given : mass of electron is 9×10^{-31} kg, h =6.6×10^{-34} J s

Official Ans. by NTA (7)

Sol. $\lambda_d = \frac{h}{mv} = \frac{h}{\sqrt{2mKE}} = \frac{6.6\times10^{-34}}{\sqrt{2\times9\times10^{-31}\times4.5\times10^{-29}}}$

$= \frac{6.6\times10^{-34}}{\sqrt{9^2\times10^{-60}}}$

$= \frac{6.6\times10^{-34}}{9\times10^{-30}} = \frac{6.6}{9}\times10^{-4}$

$= 7.3 \times 10^{-5}$ m

Therefore Ans = 7

82. Number of bromo derivatives obtained on treating ethane with excess of Br_2, in diffused sunlight is…

Official Ans. by NTA (9)

Sol. $CH_3 - CH_3 + Br_2$ (Excess) $\xrightarrow{h\nu}$

Monobromo 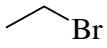

Dibromo 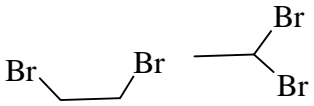

Tribromo 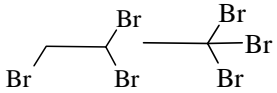

Tretrabromo 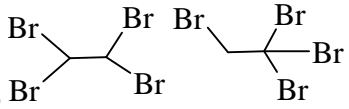

Pentabromo 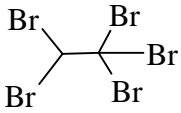

Hexabromo 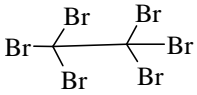

83.

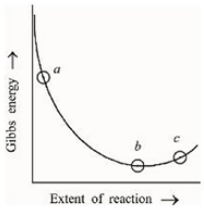

Consider the graph of Gibbs free energy G vs Extent of reaction. The number of statement/s from the following which are true with respect to points (a), (b) and (c) is……..

A. Reaction is spontaneous at (a) and (b)

B. Reaction is at equilibrium at point (b) and non-spontaneous at point (c)

C. Reaction is spontaneous at (a) and non-spontaneous at (c)

D. Reaction is non-spontaneous at (a) and (b)

Official Ans. by NTA (2)

Sol. For, Spontaneous process dG< 0

For, Equilibrium dG = 0

For, Nonspontaneous process dG > 0

∴ A Wrong

B Correct

C Correct

D Wrong

84. Mass of Urea (NH_2CONH_2) required to be dissolved in 1000 g of water to reduce the vapour pressure of water by 25% is……g. (Nearest integer)

Given: Molar mass of N. C. O and H are 14. 12. 16 and 1 2 mol^{-1} respectively.

Official Ans. by NTA (1111)

Sol. $$\frac{P^0 - P_s}{P_s} = \frac{n_{solute}}{n_{solvent}} = \frac{\frac{x}{60}}{\frac{1000}{18}} = \frac{P^0 - 0.75P^0}{0.75P^0}$$

$$\Rightarrow x = \frac{10000}{9} = 1111\,gm$$

Ans: 1111

85. The value of log K for the reaction A⇋ B at 298 K is ……. (Nearest integer)

Given: $\Delta H^0 = -54.07$ kJ mol^{-1}

$\Delta S° = 10\ JK^{-1}\ mol^{-1}$

(Take 2.303 × 8.314 × 298 = 5705)

Official Ans. by NTA (10)

Sol. $\Delta G^0 = \Delta H^0 - T\Delta S$

$\Rightarrow \Delta G^0 = (-54070 - 10 \times 298)$

Also, $\Delta G^0 = (-2.303\ RT \log K)$

$\Rightarrow (-54070 - 10 \times 298)$

$= (-2.303 \times 8.134 \times 298 \log K)$

$\Rightarrow \log K = 10$ Ans: 10

86. The number of species from the following which have square pyramidal structure is

PF_5, BrF_4^-, IF_5; BrF_5, $XeOF_4$, ICl_4^-

Official Ans. by NTA (3)

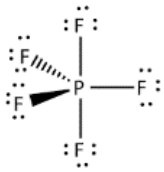

Sol. PF_5

sp^3d (0 lone pair)

Trigonal bipyramidal

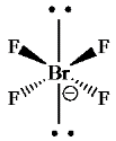

BrF_4^-,

sp^3d^2 (2 lone pair)

square planar

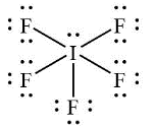

IF_5

sp^3d^2 (1 lone pair)

square pyramidal

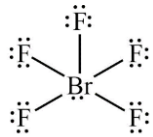

BrF_5

sp^3d^2 (1 lone pair)

square pyramidal

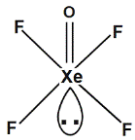

$XeOF_4$

sp^3d^2 (1 lone pair)

square pyramidal

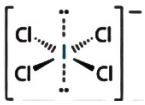

ICl_4^-

sp^3d^2 (2 lone pair)

square planar

87. Number of ambidentate ligands in a representative metal complex $[M(en)(SCN)_4]$ is

[en = ethylenediamine]

Official Ans. by NTA (4)

Sol. $[M(en)(SCN)_4]$

$S = C = N^-$

Ambidentate ligand means two ligand site, so ambidentate ligand is SCN^-.

Ans: 4

88. For the adsorption of hydrogen on platinum, the activation energy is 30 kJ mol^{-1} and for the adsorption of hydrogen on nickel, the activation energy is 41.4 kJ mol^{-1}. The logarithm of the ratio of the rates of chemisorption on equal areas of the metals at 300 K is …… (Nearest integer)

Given: ln 10 = 2. 3 R = 8.3 JK^{-1} mol^{-1}

Official Ans. by NTA (2)

Sol. $K = Ae^{-\frac{E_a}{RT}}$

$K_1 = Ae^{-\frac{(E_a)_1}{RT}}$

$K_2 = Ae^{-\frac{(E_a)_2}{RT}}$

$\frac{K_2}{K_1} = e^{\frac{(E_a)_1-(E_a)_2}{RT}}$

$\log\frac{K_2}{K_1} = \frac{(E_a)_1-(E_a)_2}{2.3RT}$

$= \frac{(41.4-30)\times1000}{2.3\times8.3\times300} = 1.99$

Ans: 2

89. If 5 moles of $BaCl_2$ is mixed with 2 moles of Na_3PO_4, the maximum number of moles of $Ba_3(PO_4)_2$ formed is…….

(Nearest integer)

Official Ans. by NTA (1)

Sol. $3BaCl_2 + 2Na_3PO_4 \rightarrow Ba_3(PO_4)_2 + 6NaCl$

5 2

Na_3PO_4 is limiting reagent.

2 mole Na_3PO_4 gives 1 mole of $Ba_3(PO_4)_2$

Ans: 1

90. In ammonium-phosphomolybdate, the oxidation state of Mo is $^+$ ……

Official Ans. by NTA (6)

Sol. $(NH_4)_3PO_4.12MoO_3$

Let X = oxidation state of Mo in MoO_3

X + (–2) × 3 = 0

X = + 6

Ans: 6