NEET SOLVED PAPER 2021

Time : 3 Hours **MM : 720**

Instruction

- This question paper contains 200 Multiple Choice Question from the subjects Physics, Chemistry & Biology (Botany & Zoology).
- There are 50 questions in each subject, divided into two Sections; section A and section B.
- Section A contains 35 questions in each subject and all questions are compulsory.
- Section B contains 15 questions from each subject out of which 10 questions are to be attempted.

PHYSICS

Section-A

1.

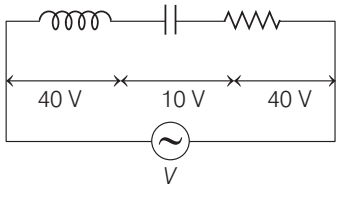

An inductor of inductance L, a capacitor of capacitance C and a resistor of resistance R are connected in series to an AC source of potential difference V volts as shown in figure.

Potential difference across L, C and R is 40 V, 10 V and 40 V, respectively. The amplitude of current flowing through L-C-R series circuit is $10\sqrt{2}$ A. The impedance of the circuit is

(a) $4\sqrt{2}\ \Omega$ (b) $5\sqrt{2}\ \Omega$ (c) $4\ \Omega$ (d) $5\ \Omega$

2.

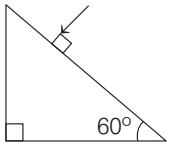

Find the value of the angle of emergence from the prism. Refractive index of the glass is $\sqrt{3}$.

(a) 60° (b) 30° (c) 45° (d) 90°

3.

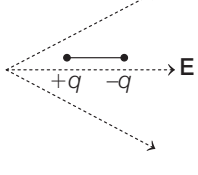

A dipole is placed in an electric field as shown. In which direction will it move?

(a) Towards the left as its potential energy will increase
(b) Towards the right as its potential energy will decrease
(c) Towards the left as its potential energy will decrease
(d) Towards the right as its potential energy will increase

4. A capacitor of capacitance C, is connected across an AC source of voltage V, given by

$$V = V_0 \sin \omega t$$

The displacement current between the plates of the capacitor, would then be given by

(a) $I_d = V_0\, \omega C \cos \omega t$ (b) $I_d = \dfrac{V_0}{\omega C} \cos \omega t$

(c) $I_d = \dfrac{V_0}{\omega C} \sin \omega t$ (d) $I_d = V_0 \omega C \sin \omega t$

5.

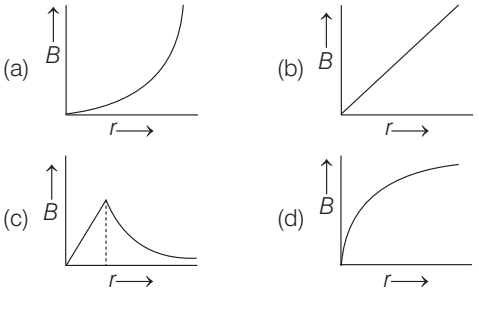

A thick current carrying cable of radius R carries current I uniformly distributed across its cross-section. The variation of magnetic field B due to the cable with the distance r from the axis of the cable is represented by

6. A convex lens A of focal length 20 cm and a concave lens B of focal length 5 cm are kept along the same axis with a distance

d between them. If a parallel beam of light falling on A leaves B as a parallel beam, then the distance d (in cm) will be

(a) 25 (b) 15 (c) 50 (d) 30

7. An electromagnetic wave of wavelength λ is incident on a photosensitive surface of negligible work function. If m mass is of photoelectron emitted from the surface has de-Broglie wavelength λ_d, then

(a) $\lambda = \left(\frac{2m}{hc}\right)\lambda_d^2$ (b) $\lambda_d = \left(\frac{2mc}{h}\right)\lambda^2$

(c) $\lambda = \left(\frac{2mc}{h}\right)\lambda_d^2$ (d) $\lambda = \left(\frac{2h}{mc}\right)\lambda_d^2$

8. **Column I** Gives certain physical terms associated with flow of current through a metallic conductor.

Column II Gives some mathematical relations involving electrical quantities. Match Column I and Column II with appropriate relations.

	Column I		Column II
A.	Drift velocity	1.	$\frac{m}{ne^2\rho}$
B.	Electrical resistivity	2.	nev_d
C.	Relaxation period	3.	$\frac{eE}{m}\tau$
D.	Current density	4.	$\frac{E}{J}$

Codes

	A	B	C	D		A	B	C	D
(a)	3	4	1	2	(b)	3	4	2	1
(c)	3	1	4	2	(d)	3	2	4	1

9. A radioactive nucleus ${}^{A}_{Z}X$ undergoes spontaneous decay in the sequence

${}^{A}_{Z}X \longrightarrow {}_{Z-1}B \longrightarrow {}_{Z-3}C \longrightarrow {}_{Z-2}D$, where Z is the atomic number of element X. The possible decay particles in the sequence are

(a) α, β^-, β^+ (b) α, β^+, β^-

(c) β^+, α, β^- (d) β^-, α, β^+

10. The effective resistance of a parallel connection that consists of four wires of equal length, equal area of cross-section and same material is 0.25 Ω. What will be the effective resistance if they are connected in series?

(a) 0.25 Ω (b) 0.5 Ω (c) 1 Ω (d) 4 Ω

11. A particle is released from height S from the surface of the Earth. At a certain height its kinetic energy is three times its potential energy. The height from the surface of earth and the speed of the particle at that instant are respectively

(a) $\frac{S}{4}, \frac{3gS}{2}$ (b) $\frac{S}{4}, \frac{\sqrt{3gS}}{2}$

(c) $\frac{S}{2}, \frac{\sqrt{3gS}}{2}$ (d) $\frac{S}{4}, \sqrt{\frac{3gS}{2}}$

12. The half-life of a radioactive nuclide is 100 h. The fraction of original activity that will remain after 150 h would be

(a) $\frac{1}{2}$ (b) $\frac{1}{2\sqrt{2}}$ (c) $\frac{2}{3}$ (d) $\frac{2}{3\sqrt{2}}$

13. A cup of coffee cools from 90°C to 80°C in t minutes, when the room temperature is 20°C. The time taken by a similar cup of coffee to cool from 80°C to 60°C at a room temperature same at 20°C, is

(a) $\frac{13}{10}t$ (b) $\frac{13}{5}t$ (c) $\frac{10}{13}t$ (d) $\frac{5}{13}t$

14. The number of photons per second on an average emitted by the source of monochromatic light of wavelength 600 nm, when it delivers the power of 3.3×10^{-3} W will be ($h = 6.6 \times 10^{-34}$ J-s)

(a) 10^{18} (b) 10^{17} (c) 10^{16} (d) 10^{15}

15. A body is executing simple harmonic motion with frequency n, the frequency of its potential energy is

(a) n (b) $2n$ (c) $3n$ (d) $4n$

16.

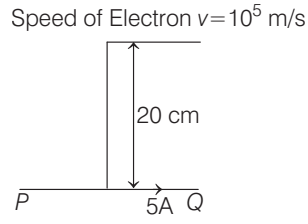

An infinitely long straight conductor carries a current of 5 A as shown. An electron is moving with a speed of 10^5 m/s parallel to the conductor. The perpendicular distance between the electron and the conductor is 20 cm at an instant. Calculate the magnitude of the force experienced by the electron at that instant.

(a) 4×10^{-20} N (b) $8\pi \times 10^{-20}$ N

(c) $4\pi \times 10^{-20}$ N (d) 8×10^{-20} N

17. If force $[F]$, acceleration $[a]$ and time $[T]$ are chosen as the fundamental physical quantities. Find the dimensions of energy.

(a) $[F][a][T]$ (b) $[F][a][T^2]$
(c) $[F][a][T^{-1}]$ (d) $[F][a^{-1}][T]$

18. Match Column l with Column ll and choose the correct match from the given choices.

	Column I		Column II
A.	Root mean square of gas molecules	1.	$\frac{1}{3}nm\bar{v}^2$
B.	Pressure exerted by ideal gas	2.	$\sqrt{\frac{3RT}{M}}$
C.	Average kinetic energy of a molecule	3.	$\frac{5}{2}RT$
D.	Total internal energy of 1 mole of a diatomic gas	4.	$\frac{3}{2}k_BT$

Codes

	A	B	C	D		A	B	C	D
(a)	3	1	4	2	(b)	2	3	4	1
(c)	2	1	4	3	(d)	3	2	1	4

19. A small block slides down on a smooth inclined plane, starting from rest at time $t = 0$. Let s_n be the distance travelled by the block in the interval $t = n - 1$ to $t = n$. Then, the ratio $\frac{s_n}{s_{n+1}}$ is

(a) $\frac{2n-1}{2n}$ (b) $\frac{2n-1}{2n+1}$
(c) $\frac{2n+1}{2n-1}$ (d) $\frac{2n}{2n-1}$

20. A nucleus with mass number 240 breaks into two fragments each of mass number 120, the binding energy per nucleon of unfragmented nuclei is 7.6 MeV while that of fragments is 8.5 MeV. The total gain in the binding energy in the process is

(a) 0.9 MeV (b) 9.4 MeV
(c) 804 MeV (d) 216 MeV

21. A screw gauge gives the following readings when used to measure the diameter of a wire

Main scale reading : 0 mm
Circular scale reading : 52 divisions

Given that, 1 mm on main scale corresponds to 100 divisions on the circular scale. The diameter of the wire from the above data is

(a) 0.52 cm (b) 0.026 cm
(c) 0.26 cm (d) 0.052 cm

22.

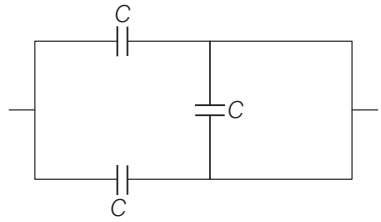

The equivalent capacitance of the combination shown in the figure is

(a) $3C$ (b) $2C$
(c) $\frac{C}{2}$ (d) $\frac{3C}{2}$

23. A lens of large focal length and large aperture is best suited as an objective of an astronomical telescope, since

(a) a large aperture contributes to the quality and visibility of the images
(b) a large area of the objective ensures better light gathering power
(c) a large aperture provides a better resolution
(d) All of the above

24. Two charged spherical conductors of radii R_1 and R_2 are connected by a wire. Then, the ratio of surface charge densities of the spheres (σ_1 / σ_2) is

(a) $\frac{R_1}{R_2}$ (b) $\frac{R_2}{R_1}$ (c) $\sqrt{\left(\frac{R_1}{R_2}\right)}$ (d) $\frac{R_1^2}{R_2^2}$

25. A spring is stretched by 5 cm by a force 10 N. The time period of the oscillations when a mass of 2 kg is suspended by it is

(a) 0.0628 s (b) 6.28 s
(c) 3.14 s (d) 0.628 s

26. For a plane electromagnetic wave propagating in x-direction, which one of the following combination gives the correct possible directions for electric field (E) and magnetic field (B) respectively?

(a) $\hat{j} + \hat{k}, \hat{j} + \hat{k}$ (b) $-\hat{j} + \hat{k}, -\hat{j} - \hat{k}$
(c) $\hat{j} + \hat{k}, -\hat{j} - \hat{k}$ (d) $-\hat{j} + \hat{k}, -\hat{j} + \hat{k}$

27. The escape velocity from the Earth's surface is v. The escape velocity from the surface of another planet having a radius, four times that of Earth and same mass density is

(a) v (b) $2v$ (c) $3v$ (d) $4v$

28. In a potentiometer circuit, a cell of emf 1.5 V gives balance point at 36 cm length of wire. If another cell of emf 2.5 V replaces the first cell, then at what length of the wire, the balance point occurs?

(a) 60 cm (b) 21.6 cm (c) 64 cm (d) 62 cm

29. The velocity of a small ball of mass M and density d when dropped in a container filled with glycerine becomes constant after some time. If the density of glycerine is $d/2$, then the viscous force acting on the ball will be

(a) $\frac{Mg}{2}$ (b) Mg (c) $\frac{3}{2}Mg$ (d) $2Mg$

30. A parallel plate capacitor has a uniform electric field $\mathbf{E}$ in the space between the plates. If the distance between the plates is d and the area of each plate is A, the energy stored in the capacitor is (ε_0 = permittivity of free space).

(a) $\frac{1}{2}\varepsilon_0 E^2$ (b) $\varepsilon_0 EAd$ (c) $\frac{1}{2}\varepsilon_0 E^2 Ad$ (d) $\frac{E^2 Ad}{\varepsilon_0}$

31. The electron concentration in an n-type semiconductor is the same as hole concentration in a p-type semiconductor. An external field (electric) is applied across each of them. Compare the currents in them.

(a) Current in n-type = Current in p-type
(b) Current in p-type > Current in n-type
(c) Current in n-type > Current in p-type
(d) No current will flow in p-type. current will only flow in n-type

32. Consider the following statements (A) and (B) and identify the correct answer.

(A) A Zener diode is connected in reverse bias, when used as a voltage regulator.

(B) The potential barrier of p-n junction lies between 0.1 V to 0.3 V.

(a) (A) and (B) both are correct.
(b) (A) and (B) both are incorrect.
(c) (A) is correct and (B) is incorrect.
(d) (A) is incorrect but (B) is correct.

33. Polar molecules are the molecules

(a) having zero dipole moment
(b) acquire a dipole moment only in the presence of electric field due to displacement of charges.
(c) acquire a dipole moment only when magnetic field is absent
(d) having a permanent electric dipole moment

34. If E and G respectively denote energy and gravitational constant. then $\frac{E}{G}$ has the dimensions of

(a) $[M^2][L^{-1}][T^0]$
(b) $[M][L^{-1}][T^{-1}]$
(c) $[M][L^0][T^0]$
(d) $[M^2][L^{-2}][T^{-1}]$

35. Water falls from a height of 60 m at the rate of 15 kg/s to operate a turbine. The losses due to frictional force are 10% of the input energy. How much power is generated by the turbine? ($g = 10\ \text{m/s}^2$)

(a) 10.2 kW (b) 8.1 kW
(c) 12.3 kW (d) 7.0 kW

Section-B

36. A car starts from rest and accelerates at $5\ \text{m/s}^2$. At $t = 4$s, a ball is dropped out of a window by a person sitting in the car. What is the velocity and acceleration of the ball at $t = 6$ s? (Take, $g = 10\ \text{m/s}^2$)

(a) 20 m/s, $5\ \text{m/s}^2$ (b) 20 m/s, 0
(c) $20\sqrt{2}$ m/s, 0 (d) $20\sqrt{2}$ m/s, $10\ \text{m/s}^2$

37.

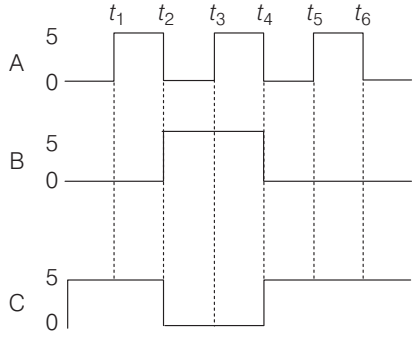

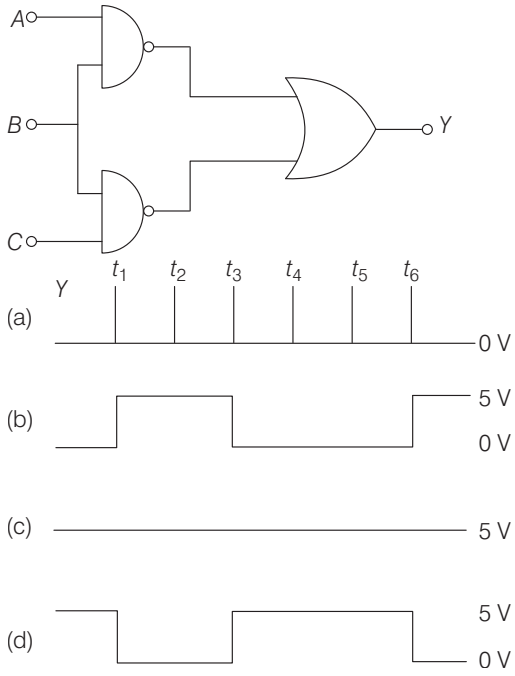

For the given circuit, the input digital signals are applied at the terminals A, B and C. What would be the output at the terminal?

38. A ball of mass 0.15 kg is dropped from a height 10 m, strikes the ground and rebounds to the same height. The magnitude of impulse imparted to the ball is nearly ($g = 10$ m/s^2)

(a) 0 (b) 4.2 kg-m/s
(c) 2.1 kg-m/s (d) 1.4 kg-m/s

39.

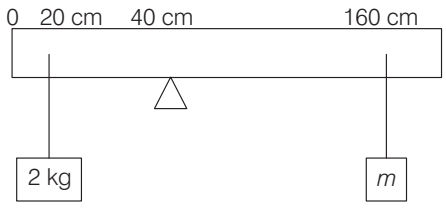

A uniform rod of length 200 cm and mass 500 g is balanced on a wedge placed at 40 cm mark. A mass of 2 kg is suspended from the rod at 20 cm and another unknown mass m is suspended from the rod at 160 cm mark as shown in the figure. Find the value of m such that the rod is in equilibrium. ($g = 10$ m/s^2)

(a) $\frac{1}{2}$ kg (b) $\frac{1}{3}$ kg (c) $\frac{1}{6}$ kg (d) $\frac{1}{12}$ kg

40.

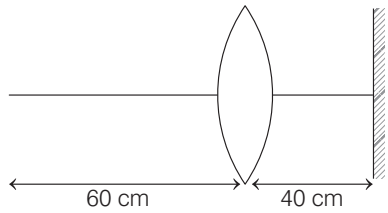

A point object is placed at a distance of 60 cm from a convex lens of focal length 30 cm. If a plane mirror were put perpendicular to the principal axis of the lens and at a distance of 40 cm from it, the final image would be formed at a distance of

(a) 20 cm from the lens, it would be a real image
(b) 30 cm from the lens, it would be a real image
(c) 30 cm from the plane mirror, it would be a virtual image
(d) 20 cm from the plane mirror, it would be a virtual image

41. A step down transformer connected to an AC mains supply of 220 V is made to operate at 11 V, 44 W lamp. Ignoring power losses in the transformer, what is the current in the primary circuit ?

(a) 0.2 A (b) 0.4 A (c) 2 A (d) 4 A

42.

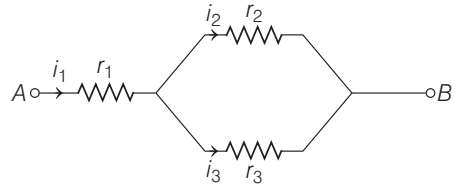

Three resistors having resistances r_1, r_2 and r_3 are connected as shown in the given circuit. The ratio $\frac{i_3}{i_1}$ of currents in terms of resistances used in the circuit is

(a) $\frac{r_1}{r_2 + r_3}$ (b) $\frac{r_2}{r_2 + r_3}$
(c) $\frac{r_1}{r_1 + r_2}$ (d) $\frac{r_2}{r_1 + r_3}$

43. In the product

$$\mathbf{F} = q(\mathbf{v} \times \mathbf{B})$$
$$= q\mathbf{v} \times (B\hat{\mathbf{i}} + B\hat{\mathbf{j}} + B_0\hat{\mathbf{k}})$$

For $q = 1$ and $\mathbf{v} = 2\hat{\mathbf{i}} + 4\hat{\mathbf{j}} + 6\hat{\mathbf{k}}$ and $\mathbf{F} = 4\hat{\mathbf{i}} - 20\hat{\mathbf{j}} + 12\hat{\mathbf{k}}$

What will be the complete expression for $\mathbf{B}$?

(a) $-8\hat{i} - 8\hat{j} - 6\hat{k}$ (b) $-6\hat{i} - 6\hat{j} - 8\hat{k}$
(c) $8\hat{i} + 8\hat{j} - 6\hat{k}$ (d) $6\hat{i} + 6\hat{j} - 8\hat{k}$

44. A particle of mass m is projected with a velocity $v = kv_e (k < 1)$ from the surface of the Earth.
(Here, v_e = escape velocity)
The maximum height above the surface reached by the particle is

(a) $R\left(\frac{k}{1-k}\right)^2$ (b) $R\left(\frac{k}{1+k}\right)^2$
(c) $\frac{R^2k}{1+k}$ (d) $\frac{Rk^2}{1-k^2}$

45. Twenty seven drops of same size are charged at 220 V each. They combine to form a bigger drop. Calculate the potential of the bigger drop.
(a) 660 V (b) 1320 V (c) 1520 V (d) 1980 V

46. A series L-C-R circuit containing 5.0 H inductor, 80 μF capacitor and 40 Ω resistor is connected to 230 V variable frequency AC source. The angular frequencies of the source at which power transferred to the circuit is half the power at the resonant angular frequency are likely to be
(a) 25 rad/s and 75 rad/s (b) 50 rad/s and 25 rad/s
(c) 46 rad/s and 54 rad/s (d) 42 rad/s and 58 rad/s

47. A uniform conducting wire of length $12a$ and resistance R is wound up as a current (I) carrying coil in the shape of
1. an equilateral triangle of side a.
2. a square of side a.
The magnetic dipole moments of the coil in each case respectively are
(a) $\sqrt{3}\,Ia^2$ and $3\,Ia^2$ (b) $3\,Ia^2$ and Ia^2
(c) $3\,Ia^2$ and $4\,Ia^2$ (d) $4\,Ia^2$ and $3\,Ia^2$

48. From a circular ring of mass M and radius R, an arc corresponding to a 90° sector is removed. The moment of inertia of the remaining part of the ring about an axis passing through the centre of the ring and perpendicular to the plane of the ring is K times MR^2. Then, the value of K is
(a) $\frac{3}{4}$ (b) $\frac{7}{8}$ (c) $\frac{1}{4}$ (d) $\frac{1}{8}$

49. Two conducting circular loops of radii R_1 and R_2 are placed in the same plane with their centres coinciding. If $R_1 >> R_2$, the mutual inductance M between them will be directly proportional to
(a) $\frac{R_1}{R_2}$ (b) $\frac{R_2}{R_1}$ (c) $\frac{R_1^2}{R_2}$ (d) $\frac{R_2^2}{R_1}$

50. A particle moving in a circle of radius R with a uniform speed takes a time T to complete one revolution.
If this particle were projected with the same speed at an angle θ to the horizontal, the maximum height attained by it equals $4R$. The angle of projection θ is then given by
(a) $\theta = \cos^{-1}\left(\frac{gT^2}{\pi^2 R}\right)^{\frac{1}{2}}$ (b) $\theta = \cos^{-1}\left(\frac{\pi^2 R}{gT^2}\right)^{\frac{1}{2}}$
(c) $\theta = \sin^{-1}\left(\frac{\pi^2 R}{gT^2}\right)^{\frac{1}{2}}$ (d) $\theta = \sin^{-1}\left(\frac{2gT^2}{\pi^2 R}\right)^{\frac{1}{2}}$

CHEMISTRY

Section-A

51. Given below are two statements.
Statement I Aspirin and paracetamol belong to the class of narcotic analgesics.
Statement II Morphine and heroin are non-narcotic analgesics.
In the light of the above statements, choose the correct answer from the options given below.
(a) Both Statement I and Statement II are true.
(b) Both Statement I and Statement II are false.
(c) Statement I is true but Statement II is false.
(d) Statement I is false but Statement I is true.

52. The correct structure of 2,6-dimethyl-dec-4-ene is

(a) 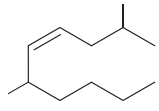
(b) 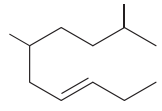
(c) 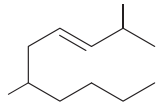
(d) 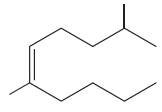

53. BF_3 is planar and electron deficient compound. Hybridisation and number of electrons around the central atom, respectively are

(a) sp^3 and 4 (b) sp^3 and 6

(c) sp^2 and 6 (d) sp^2 and 8

54. Noble gases are named because of their inertness towards reactivity. Identify an incorrect statement about them.

(a) Noble gases are sparingly soluble in water.

(b) Noble gases have very high melting and boiling points.

(c) Noble gases have weak dispersion forces.

(d) Noble gases have large positive values of electron gain enthalpy.

55. The molar conductance of NaCl, HCl and CH_3COONa at infinite dilution are 126.45, 426.16 and 91.0 S cm^2 mol^{-1} respectively. The molar conductance of CH_3COOH at infinite dilution is
Choose the right option for your answer.

(a) 201.28 S cm^2 mol^{-1}

(b) 390.71 S cm^2 mol^{-1}

(c) 698.28 S cm^2 mol^{-1}

(d) 540.48 S cm^2 mol^{-1}

56. The right option for the statement "Tyndall effect is exhibited by", is

(a) NaCl solution (b) glucose solution

(c) starch solution (d) urea solution

57. The RBC deficiency is deficiency disease of

(a) vitamin-B_{12} (b) vitamin-B_6

(c) vitamin-B_1 (d) vitamin-B_2

58. Dihedral angle of least stable conformer of ethane is

(a) 120° (b) 180° (c) 60° (d) 0°

59. The incorrect statement among the following is

(a) actinoid contraction is greater for element to element than lanthanoid contraction.

(b) most of the trivalent lanthanoid ions are colourless in the solid state.

(c) lanthanoids are good conductors of heat and electricity.

(d) actinoids are highly reactive metals, especially when finely divided.

60. The major product formed in dehydrohalogenation reaction of 2-bromo pentane is pent-2-ene. This product formation is based on

(a) Saytzeff's rule (b) Hund's rule

(c) Hoffmann rule (d) Huckel's rule

61. Which one among the following is the correct option for right relationship between C_p and C_V for one mole of ideal gas?

(a) $C_p + C_V = R$ (b) $C_p - C_V = R$

(c) $C_p = RC_V$ (d) $C_V = RC_p$

62. Which one of the following polymers is prepared by addition polymerisation?

(a) Teflon (b) Nylon-66

(c) Novolac (d) Dacron

63. What is the IUPAC name of the organic compound formed in the following chemical reaction ?

$$\text{Acetone} \xrightarrow[\text{(ii) } H_2O,\ H^+]{\text{(i) } C_2H_5MgBr,\ \text{Dry ether}} \text{product}$$

(a) 2-methyl propan 2-ol (b) pentan-2-ol

(c) pentan-3-ol (d) 2-methyl butan-2-ol

64. Match List-I with List-II.

	List-I		List-II
A.	PCl_5	I.	Square pyramidal
B.	SF_6	II.	Trigonal planar
C.	BrF_5	III.	Octahedral
D.	BF_3	IV.	Trigonal bipyramidal

Choose the correct answer from the options given below

	A	B	C	D
(a)	IV	III	I	II
(b)	II	III	IV	I
(c)	III	I	IV	II
(d)	IV	III	II	I

65. Which one of the following methods can be used to obtain highly pure metal which is liquid at room temperature?

(a) Electrolysis (b) Chromatography

(c) Distillation (d) Zone refining

66.

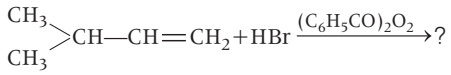

The major product of the following chemical reaction is

(a) 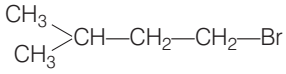

(b) 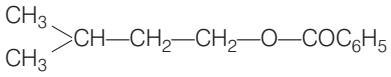

(c) 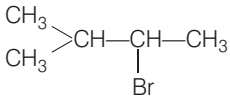

(d) 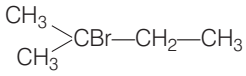

67. Tritium, a radioactive isotope of hydrogen, emits which of the following particles?

(a) Beta (β^-)
(b) Alpha (α)
(c) Gamma (γ)
(d) Neutron (n)

68. The correct sequence of bond enthalpy of 'C—X' bond is

(a) $CH_3—F < CH_3—Cl < CH_3—Br < CH_3—I$
(b) $CH_3—F > CH_3—Cl > CH_3—Br > CH_3—I$
(c) $CH_3—F < CH_3—Cl > CH_3—Br > CH_3—I$
(d) $CH_3—Cl > CH_3—F > CH_3—Br > CH_3—I$

69. Right option for the number of tetrahedral and octahedral voids in hexagonal primitive unit cell are

(a) 8, 4 (b) 6, 12
(c) 2, 1 (d) 12, 6

70. Which of the following reactions is the metal displacement reaction ? Choose the right option.

(a) $2KClO_3 \xrightarrow{\Delta} 2KCl + 3O_2$
(b) $Cr_2O_3 + 2Al \xrightarrow{\Delta} Al_2O_3 + 2Cr$
(c) $Fe + 2HCl \longrightarrow FeCl_2 + H_2 \uparrow$
(d) $2Pb(NO_3)_2 \longrightarrow 2PbO + 4NO_2 + O_2 \uparrow$

71. Choose the correct option for graphical representation of Boyle's law, which shows a graph of pressure *vs* volume of a gas at different temperatures

(a)
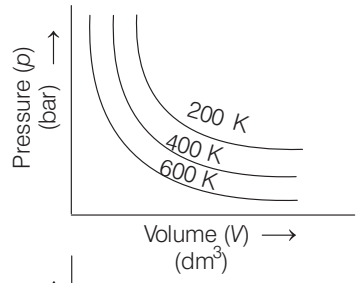

(b)
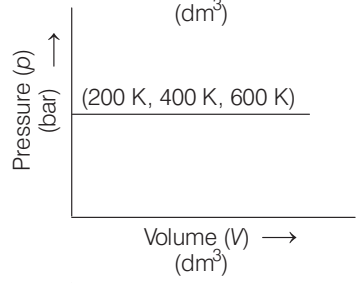

(c)
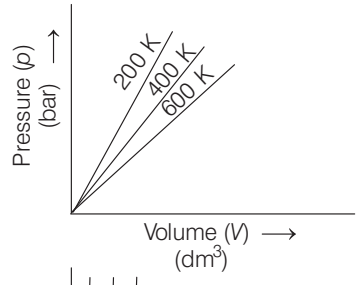

(d)
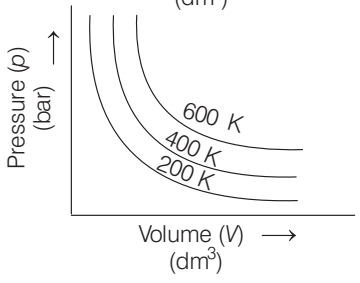

72. The pK_b of dimethyl amine and pK_a of acetic acid are 3.27 and 4.77 respectively at T(K). The correct option for the pH of dimethyl ammonium acetate solution is

(a) 8.50 (b) 5.50 (c) 7.75 (d) 6.25

73. Among the following alkaline earth metal halides, one which is covalent and soluble in organic solvents is

(a) calcium chloride (b) strontium chloride
(c) magnesium chloride (d) beryllium chloride

74. The maximum temperature that can be achieved in blast furnace is

(a) upto 1200 K (b) upto 2200 K
(c) upto 1900 K (d) upto 5000 K

75. Ethylene diaminetetraacetate (EDTA) ion is
(a) hexadentate ligand with four O and two N donor atoms
(b) unidentate ligand
(c) bidentate ligand with two N donor atoms
(d) tridentate ligand with three N donor atoms

76. The following solutions were prepared by dissolving 10 g of glucose ($C_6H_{12}O_6$) in 250 mL of water (p_1), 10 g of urea (CH_4N_2O) in 250 mL of water (p_2) and 10 g of sucrose ($C_{12}H_{22}O_{11}$) in 250 mL of water (p_3). The right option for the decreasing order of osmotic pressure of these solutions is
(a) $p_2 > p_1 > p_3$ (b) $p_1 > p_2 > p_3$
(c) $p_2 > p_3 > p_1$ (d) $p_3 > p_1 > p_2$

77. **Statement I** Acid strength increases in the order given as

$$HF << HCl << HBr << HI.$$

Statement II As the size of the elements F, Cl, Br and HI increases down the group. the bond strength of HF, HCl, HBr and HI decreases and so the acid strength increases.

In the light of the above statements, choose the correct answer from the options given below.
(a) Both Statement I and Statement II are true.
(b) Both Statement I and Statement II are false.
(c) Statement I is true but Statement II is false.
(d) Statement I is false but Statement II is true.

78. The structures of beryllium chloride in solid state and vapour phase, are
(a) chain and dimer, respectively
(b) linear in both
(c) dimer and linear, respectively
(d) chain in both

79. For a reaction, $A \rightarrow B$, enthalpy of reaction is -4.2 kJ mol^{-1} and enthalpy of activation is 9.6 kJ mol^{-1}. The correct potential energy profile for the reaction is shown in option.

(a)
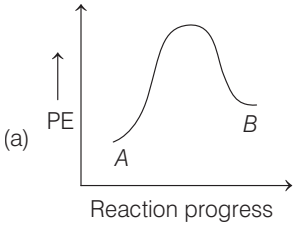

(b)
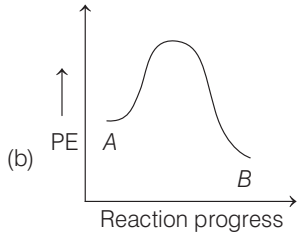

(c)
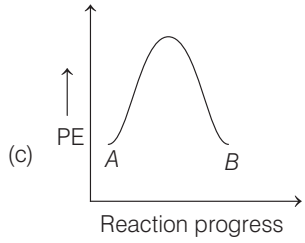

(d)
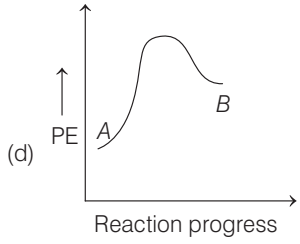

80. Zr ($Z = 40$) and Hf ($Z = 72$) have similar atomic and ionic radii because of
(a) belonging to same group
(b) diagonal relationship
(c) lanthanoid contraction
(d) having similar chemical properties

81. A particular station of All India Radio, New Delhi, broadcasts on a frequency of 1,368 kHz (kilohertz). The wavelength of the electromagnetic radiation emitted by the transmitter is
[Speed of light, $c = 3.0 \times 10^3$ ms^{-1}]
(a) 219.3 m (b) 219.2 m
(c) 2192 m (d) 21.92 cm

82. An organic compound contains 78% (by wt.) carbon and remaining percentage of hydrogen. The right option for the empirical formula of this compound is [At. wt. of C is 12, H is 1]
(a) CH (b) CH_2 (c) CH_3 (d) CH_4

83. The compound which shows metamerism is
(a) C_5H_{12} (b) C_3H_8O (c) C_3H_6O (d) $C_4H_{10}O$

84. Identify the compound that will react with Hinsberg's reagent to give a solid which dissolves in alkali.

(a) 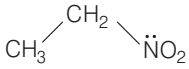

(b) 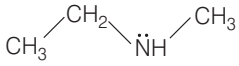

(c) 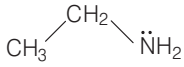

(d) 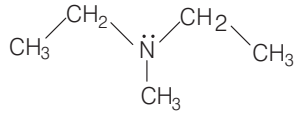

85. The correct option for the number of body centred unit cells in all 14 types of Bravais lattice unit cell is

(a) 7 (b) 5 (c) 2 (d) 3

Section-B

86. Match List-I with List-II.

	List-I		List-II
A.	$[Fe(CN)_6]^{3-}$	1.	5.92 BM
B.	$[Fe(H_2O)_6]^{3+}$	2.	0 BM
C.	$[Fe(CN)_6]^{4-}$	3.	4.90 BM
D.	$[Fe(H_2O)_6]^{2+}$	4.	1.73 BM

Choose the correct answer from the options given below

	A	B	C	D		A	B	C	D
(a)	4	2	1	3	(b)	2	4	3	1
(c)	1	3	4	2	(d)	4	1	2	3

87. Choose the correct option for the total pressure (in atm) in a mixture of 4g O_2 and 2 g H_2 confined in a total volume of one litre at 0°C is

[Given, $R = 0.082$ L atm $mol^{-1}K^{-1}$, T = 273K]

(a) 2.518 (b) 2.602 (c) 25.18 (d) 26.02

88. $CH_3CH_2COO^-Na^+ \xrightarrow[\text{Heat}]{\text{NaOH}+?} CH_3CH_3 + Na_2CO_3$

Consider the above reaction and identify the missing reagent/chemical.

(a) B_2H_6 (b) Red phosphorus

(c) CaO (d) DIBAL-H

89. For irreversible expansion of an ideal gas under isothermal condition the correct option is

(a) $\Delta U = 0, \Delta S_{total} = 0$

(b) $\Delta U \neq 0, \Delta S_{total} \neq 0$

(c) $\Delta U = 0, \Delta S_{total} \neq 0$

(d) $\Delta U \neq 0, \Delta S_{total} = 0$

90. In which one of the following arrangements the given sequence is not strictly according to the properties indicated against it?

(a) $HF < HCl < HBr < HI$: Increasing acidic strength

(b) $H_2O < H_2S < H_2Se < H_2Te$: Increasing pK_a values

(c) $NH_3 < PH_3 < AsH_3 < SbH_3$: Increasing acidic character

(d) $CO_2 < SiO_2 < SnO_2 < PbP_2$: Increasing oxidising power

91. The molar conductivity of 0.007 M acetic acid is 20 S cm^2 mol^{-1}. What is the dissociation constant of acetic acid ? Choose the correct option.

[$\lambda^\circ_H = 350$ S cm^2 mol^{-1}, $\lambda^\circ_{CH_3COO^-} = 50$ S cm^2 mol^{-1}]

(a) 1.75×10^{-4} mol^{-1} L^{-1}

(b) 2.50×10^{-4} mol^{-1} L^{-1}

(c) 1.75×10^{-5} mol^{-1} L^{-1}

(d) 2.50×10^{-5} mol^{-1} L^{-1}

92. The slope of Arrhenius plot $\left(\ln k \text{ vs} \frac{1}{T}\right)$ of first order reaction is -5×10^3K. The value of E_a of the reaction is

[Given, $R = 8.314$ JK^{-1} mol^{-1}]

(a) 41.5 kJ mol^{-1} (b) 83.0 kJ mol^{-1}

(c) 166 kJ mol^{-1} (d) – 83 kJ mol^{-1}

93.

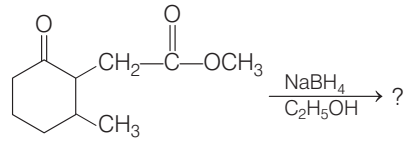

The product formed in the following chemical reaction is

(a) 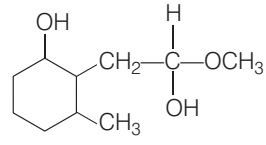

(b) 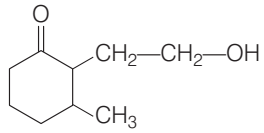

(c) 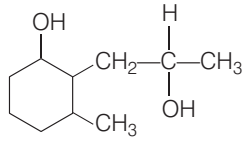

(d) 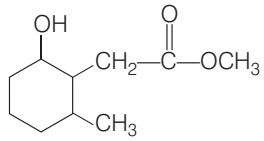

94. Match List-I with List-II.

	List-I		List-II
A.	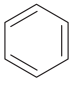 $\xrightarrow[\text{Anhyd. } AlCl_3/CuCl]{CO, HCl}$	1.	Hell-Volhard-Zelinsky reaction
B.	$R—\overset{O}{\overset{\|\|}{C}}—CH_3 + NaOX \longrightarrow$	2.	Gattermann-Koch reaction
C.	$R—CH_2—OH + R'COOH \xrightarrow{\text{Conc. } H_2SO_4}$	3.	Haloform reaction
D.	$R—CH_2—COOH \xrightarrow[\text{(ii) } H_2O]{\text{(i) } X_2/\text{Red P}}$	4.	Esterification

Choose the correct answer from the options given below.

	A	B	C	D		A	B	C	D
(a)	4	1	2	3	(b)	3	2	1	4
(c)	1	4	3	2	(d)	2	3	4	1

95. Which of the following molecules is non-polar in nature?

(a) $POCl_3$ (b) CH_2O (c) $SbCl_5$ (d) NO_2

96. From the following pairs of ion which one is not an iso-electronic pair?

(a) O^{2-}, F^- (b) Na^+, Mg^{2+}
(c) Mn^{2+}, Fe^{3+} (d) Fe^{2+}, Mn^{2+}

97. The correct option for the value of vapour pressure of a solution at 45°C with benzene to octane in molar ratio 3 : 2 is

[At 45°C vapour pressure of benzene is 280 mm Hg and that of octane is 420 mm Hg. Assume ideal gas].

(a) 160 mm of Hg (b) 168 mm of Hg
(c) 336 mm of Hg (d) 350 mm of Hg

98. Match List-I with List-II.

	List-I		List-II
A.	$2SO_2(g) + O_2(g) \longrightarrow 2SO_3(g)$	1.	Acid rain
B.	$HOCl(g) \xrightarrow{h\nu} \dot{O}H + \dot{C}l$	2.	Smog
C.	$CaCO_3 + H_2SO_4 \longrightarrow CaSO_4 + H_2O + CO_2$	3.	Ozone depletion
D.	$NO_2(g) \xrightarrow{h\nu} NO(g) + O(g)$	4.	Tropospheric pollution

Choose the correct answer from the options given below

	A	B	C	D		A	B	C	D
(a)	1	2	3	4	(b)	2	3	4	1
(c)	4	3	1	2	(d)	3	2	4	1

99.

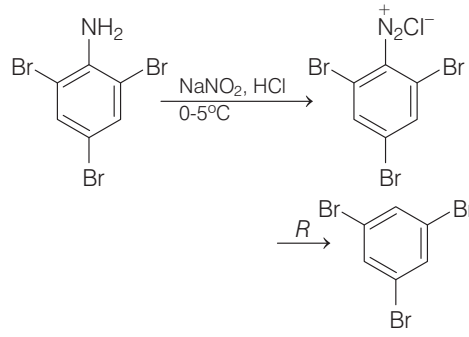

The reagent '*R*' in the given sequence of chemical reaction is

(a) H_2O (b) CH_3CH_2OH
(c) HI (d) CuCN / KCN

100.

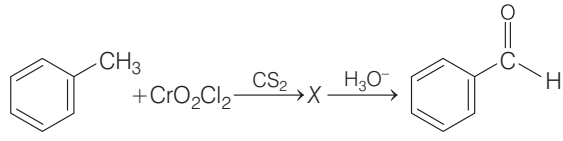

The intermediate compound '*X*' in the following chemical reaction is

(a) 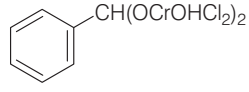

(b) 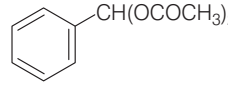

(c) 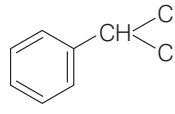

(d) 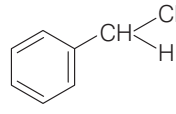

BOTANY

Section-A

101. Inspite of interspecific competition in nature, which mechanism the competing species might have evolved for their survival ?

(a) Resource partitioning (b) Competitive release
(c) Mutualism (d) Predation

102. Match the List-I with List - II.

	List-I		List-II
A.	Cells with active cell division capacity	1.	Vascular tissues
B.	Tissue having all cells similar in structure and function	2.	Meristematic tissue
C.	Tissue having different types of cells	3.	Sclereids
D.	Dead cells with highly thickened walls and narrow lumen	4.	Simple tissue

Select the correct answer from the options given below.

	A	B	C	D		A	B	C	D
(a)	2	4	1	3	(b)	4	3	2	1
(c)	1	2	3	4	(d)	3	2	4	1

103. During the purification process for recombinant DNA technology, addition of chilled ethanol precipitates out

(a) RNA (b) DNA
(c) histones (d) polysaccharides

104. Match the List-I with List-II.

	List-I		List-II
A.	Cohesion	1.	More attraction in liquid phase
B.	Adhesion	2.	Mutual attraction among water molecules
C.	Surface tension	3.	Water loss in liquid phase
D.	Guttation	4.	Attraction towards polar surfaces

Choose the correct answer from the options given below.

	A	B	C	D		A	B	C	D
(a)	2	4	1	3	(b)	4	3	2	1
(c)	3	1	4	2	(d)	2	1	4	3

105. The term used for transfer of pollen grains from anthers of one plant to stigma of a different plant which, during pollination, brings genetically different types of pollen grains to stigma is

(a) xenogamy (b) geitonogamy
(c) chasmogamy (d) cleistogamy

106. Which of the following stages of meiosis involves division of centromere?

(a) Metaphase-I (b) Metaphase-II
(c) Anaphase-II (d) Telophase-II

107. Which of the íollowing is a correct sequence of steps in a PCR (Polymerase Chain Reaction)?

(a) Denaturation, Annealing, Extension
(b) Denaturation, Extension, Annealing
(c) Extension, Denaturation, Annealing
(d) Annealing, Denaturation, Extension

108. Gemmae are present in

(a) mosses (b) pteridophytes
(c) some gymnosperms (d) some liverworts

109. The production of gametes by the parents, formation of zygote, the F_1 and F_2 plants, can be understood from a diagram called

(a) Bullet square (b) Punch square
(c) Punnett square (d) Net square

110. The factor that leads to Founder effect in a population is

(a) natural selection (b) genetic recombination
(c) mutation (d) genetic drift

111. Genera like *Selaginella* and *Salvinia* produces two kinds of spores. Such plants are known as

(a) homosorus (b) heterosorus
(c) homosporous (d) heterosporous

112. Plants follow different pathways in response to environment or phases of life to form different kinds of structures. This ability is called

(a) elasticity (b) flexibility
(c) plasticity (d) maturity

113. Which of the following are not secondary metabolites in plants?

(a) Morphine, codeine (b) Amino acids, glucose
(c) Vinblastine, curcumin (d) Rubber, gums

114. Complete the flow chart on central dogma

$$\text{(a)}\ \circlearrowright\text{DNA} \xrightarrow{\text{(b)}} m\text{RNA} \xrightarrow{\text{(c)}} \text{(d)}$$

(a) (a)-Replication: (b)-Transcription; (c)-Transduction: (d)-Protein
(b) (a)-Translation: (b)-Replication; (c)-Transcription: (d)-Transduction
(c) (a)-Replication: (b)-Transcription; (c)-Translation (d)-Protein
(d) (a)-Transduction; (b)-Translation (c)-Replication; (d)-Protein

115. When the centromere is situated in the middle of two equal arms of chromosomes, the chromosome is referred as

(a) metacentric (b) telocentric
(c) sub-metacentric (d) acrocentric

116. DNA strands on a gel stained with ethidium bromide when viewed under UV radiation, appear as

(a) yellow bands (b) bright orange bands
(c) dark red bands (d) bright blue bands

117. The site of perception of light in plants during photoperiodism is

(a) shoot apex (b) stem
(c) axillary bud (d) leaf

118. When gene targetting involving gene amplification is attempted in an individual's tissue to treat disease, it is known as

(a) biopiracy (b) gene therapy
(c) molecular diagnosis (d) safety testing

119. Which of the following plant is monoecious?

(a) *Carica papaya*
(b) *Chara*
(c) *Marchantia polymorpha*
(d) *Cycas circinalis*

120. Which of the following is not an application of PCR (Polymerase Chain Reaction)?

(a) Molecular diagnosis
(b) Gene amplification
(c) Purification of isolated protein
(d) Detection of gene mutation

121. Match the List-I with List-II.

	List-I		List-II
A.	Cristae	1.	Primary constriction in chromosome
B.	Thylakoids	2.	Disc-shaped sacs in Golgi apparatus
C.	Centromere	3.	Infoldings in mitochondria
D.	Cisternae	4.	Flattened membranous sacs in stoma of plastids

Choose the correct answer from the options given below.

	A	B	C	D		A	B	C	D
(a)	4	3	2	1	(b)	1	4	3	2
(c)	3	4	1	2	(d)	2	3	4	1

122. Diadelphous stamens are found in

(a) China rose (b) *Citrus*
(c) Pea (d) China rose and *Citrus*

123. Match the List -I with List - II.

	List-I		List-II
A.	Protoplast fusion	1.	Totipotency
B.	Plant tissue culture	2.	Pomato
C.	Meristem culture	3.	Somaclones
D.	Micropropagation	4.	Virus free plants

Choose tho correct answer from the options given below.

	A	B	C	D		A	B	C	D
(a)	3	4	2	1	(b)	2	1	4	3
(c)	3	4	1	2	(d)	4	3	2	1

124. Amensalism can be represented as

(a) species A (–) : species B (0)
(b) species A (+) : species B (+)
(c) species A (–) : species B (–)
(d) species A (+) : species B (0)

125. Which of the following is an incorrect statement?

(a) Mature sieve tube elements possess a conspicuous nucleus and usual cytoplasmic organelles
(b) Microbodies are present both in plant and animal cells
(c) The perinuclear space forms a barrier between the materials present inside the nucleus and that of the cytoplasm
(d) Nuclear pores act as passages for proteins and RNA molecules in both directions between nucleus and cytoplasm

126. A typical angiosperm embryo sac at maturity is
(a) 8-nucleate and 7-celled
(b) 7-nucleate and 8-celled
(c) 7-nucleate and 7-celled
(d) 8-nucleate and 8-celled

127. Which of the following algae contains mannitol as reserve food material ?
(a) *Ectocarpus* (b) *Gracilaria*
(c) *Volvox* (d) *Ulothrix*

128. The plant hormone used to destroy weeds in a field is
(a) IAA (b) NAA
(c) 2,4-D (c) IBA

129. The amount of nutrients, such as carbon, nitrogen, phosphorus and calcium present in the soil at any given time, is referred as
(a) climax (b) Climax community
(c) standing state (d) standing crop

130. Mutations in plant cells can be induced by
(a) kinetin (b) infrared rays
(c) gamma rays (d) zeatin

131. Which of the following statement is not correct?
(a) Pyramid of biomass in sea is generally inverted
(b) Pyramid of biomass in sea is generally upright
(c) Pyramid of energy is always upright
(d) Pyramid of numbers in a grassland ecosystem is upright

132. In the equation GPP – R = NPP, R represents
(a) radiant energy
(b) retardation factor
(c) environment factor
(d) respiration losses

133. Which of the following algae produces carrageen?
(a) Green algae (b) Brown algae
(c) Red algae (d) Blue-green algae

134. The first stable product of CO_2 fixation in *Sorghum* is
(a) pyruvic acid (b) oxaloacetic acid
(c) succinic acid (d) phosphoglyceric acid

135. Match the List -I with List - II.

	List-I		List-II
A.	Lenticels	1.	Phellogen
B.	Cork cambium	2.	Suberin deposition
C.	Secondary cortex	3.	Exchange of gases
D.	Cork	4.	Phelloderm

Choose the correct answer from the options given below.

	A	B	C	D		A	B	C	D
(a)	4	1	3	2	(b)	3	1	4	2
(c)	2	3	4	1	(d)	4	2	1	3

Section-B

136. Which of the following statement is incorrect ?
(a) During aerobic respiration, role of oxygen is limited to the terminal stage
(b) In ETC (Electron Transport Chain), one molecule of $NADH + H^+$ gives rise to 2 ATP molecules and one $FADH_2$ gives rise to 3 ATP molecules
(c) ATP is synthesised through complex V
(d) Oxidation-reduction reactions produce proton gradient in respiration

137. Match the Column -I with Column -II.

	Column I		Column II
A.	$\%\underset{+}{♂}\,K_{(5)}C_{1+2+(2)}A_{(9)+1}\underline{G}_1$	1.	Brassicaceae
B.	$\oplus\underset{+}{♂}\,K_{(5)}\overset{\frown}{C_{(5)}A_5}\underline{G}_2$	2.	Liliaceae
C.	$\oplus\underset{+}{♂}\,\overset{\frown}{P_{(3+3)}A_{3+3}}\underline{G}_3$	3.	Fabaceae
D.	$\oplus\underset{+}{♂}\,K_{2+2}C_4A_{2-4}\underline{G}_{(2)}$	4.	Solanaceae

Select the correct answer from the options given below.

	A	B	C	D		A	B	C	D
(a)	3	4	2	1	(b)	1	2	3	4
(c)	2	3	4	1	(d)	4	2	1	3

138. Match the List-I with List-II.

	List-I		List-II
A.	S-phase	1.	Proteins are synthesised
B.	G_2-phase	2.	Inactive phase
C.	Quiescent stage	3.	Interval between mitosis and initiation of DNA replication
D.	G_1-phase	4.	DNA replication

Choose the correct answer from the options given below.

	A	B	C	D
(a)	3	2	1	4
(b)	4	2	3	1
(c)	4	1	2	3
(d)	2	4	3	1

139. Plasmid pBR322 has Pst I restriction enzyme site within gene amp^R that confers ampicillin resistance. If this enzyme is used for inserting a gene for β-galactoside production and the recombinant plasmid is inserted in an *E.coli* strain

(a) it will not be able to confer ampicillin resistance to the host cell
(b) the transformed cells will have the ability to resist ampicillin as well as produce β-galactoside
(c) it will lead to lysis of host cell
(d) it will be able to produce a novel protein with dual ability

140. Identify the correct statement.

(a) In capping, methyl guanosine triphosphate is added to the 3 end of *hn*RNA
(b) RNA polymerase binds with *Rho* factor to terminate the process of transcription in bacteria
(c) The coding strand in a transcription unit is copied to an *m*RNA
(d) Split gene arrangement is characteristic of prokaryotes

141. Now-a-days, it is possible to detect the mutated gene causing cancer by allowing radioactive probe to hybridise its complimentary DNA in a clone of cells, followed by its detection using autoradiography because

(a) mutated gene partially appears on a photographic film
(b) mutated gene completely and clearly appears on a photographic film
(c) mutated gene does not appear on a photographic film as the probe has no complementarity with it
(d) mutated gene does not appear on photographic film as the probe has complementarity with it

142. In the exponential growth equation $N_t = N_0 e^{rt}$, e represents

(a) the base of number logarithms
(b) the base of exponential logarithms
(c) the base of natural logarithms
(d) the base of geometric logarithms

143. Select the correct pair.

(a) Large colourless empty cells in the epidermis of grass leaves – Subsidiary cells
(b) In dicot leaves, vascular bundles are surrounded by large thick-walled cells – Conjunctive tissue
(c) Cells of medullary rays that form part of cambial ring – Interfascicular cambium
(d) Loose parenchyma cells rupturing the epidermis and forming a lens-shaped opening in bark – Spongy parenchyma

144. In some members of which of the following pairs of families, pollen grains retain their viability for months after release?

(a) Poaceae; Rosaceae
(b) Poaceae: Leguminosae
(c) Poaceae: Solanaceae
(d) Rosaceae : Leguminosae

145. What is the role of RNA polymerase-III in the process of transcription in eukaryotes?

(a) Transcribes *r*RNAs (28S, 18S and 5.8S)
(b) Transcribes *t*RNA (5s *r*RNA and *sn*RNA)
(c) Transcribes precursor of *m*RNA
(d) Transcribes only *sn*RNAs

146. Which of the following statement is incorrect?

(a) Both ATP and NADPH + H^+ are synthesised during non-cyclic photophosphorylation
(b) Stroma lamellae have PS-I only and lack NADP reductase
(c) Grana lamellae have both PS-I and PS-II
(d) Cyclic photophosphorylation involves both PS-I and PS-II

147. Which of the following statement is correct?

(a) Fusion of two cells is called karyogamy
(b) Fusion of protoplasm between two motile or non-motile gametes is called plasmogamy
(c) Organisms that depend on living plants are called saprophytes
(d) Some of the organisms can fix atmospheric nitrogen in specialised cells called sheath cells

148. Match the List-I with List-II.

	List-I		List-II
A.	Protein	1.	C = C double bonds
B.	Unsaturated fatty acid	2.	Phosphodiester bonds
C.	Nucleic acid	3.	Glycosidic bonds
D.	Polysaccharide	4.	Peptide bonds

Choose the correct answer from the options given below.

	A	B	C	D		A	B	C	D
(a)	4	1	2	3	(b)	1	4	3	2
(c)	2	1	4	3	(d)	4	3	1	2

149. DNA fingerprinting involves identifying differences in some specific regions in DNA sequence, called as

(a) satellite DNA (b) repetitive DNA
(c) single nucleotides (d) polymorphic DNA

150. Match the Column -I with Column-II.

	Column I		Column II
A.	*Nitrococcus*	1.	Denitrification
B.	*Rhizobium*	2.	Conversion of ammonia to nitrite
C.	*Thiobacillus*	3.	Conversion of nitrite to nitrate
D.	*Nitrobacter*	4.	Conversion of atmospheric nitrogen to ammonia

Choose the correct answer from options given below.

	A	B	C	D		A	B	C	D
(a)	2	4	1	3	(b)	1	2	3	4
(c)	3	1	4	2	(d)	4	3	2	1

ZOOLOGY

Section-A

151. A specific recognition sequence identified by endonucleases to make cuts at specific positions within the DNA is

(a) degenerate primer sequence
(b) Okazaki sequences
(c) palindromic nucleotide sequence
(d) poly(A) tail sequence

152. The fruit fly has 8 chromosomes ($2n$) in each cell. During interphase of mitosis, if the number of chromosomes at G_1-phase is 8, what would be the number of chromosomes after S-phase ?

(a) 8 (b) 16
(c) 4 (d) 32

153. Which one of the following belongs to the family-Muscidae ?

(a) Firefly (b) Grasshopper
(c) Cockroach (d) Housefly

154. Succus entericus is referred to as

(a) pancreatic juice
(b) intestinal juice
(c) gastric juice
(d) chyme

155. With regard to insulin choose the correct options.

I. C-peptide is not present in mature insulin.
II. The insulin produced by *r*DNA technology has C-peptide.
III. The pro-insulin has C-peptide.
IV. A-peptide and B-peptide of insulin are interconnected by disulphide bridges.

Choose the correct answer from the options given below.

(a) II and IV (b) II and III
(c) I, III and IV (d) I and IV

156. Persons with 'AB' blood group are called as "universal recipients". This is due to

(a) absence of antigens-A and B on the surface of RBCs
(b) absence of antigens-A and B in plasma
(c) presence of antibodies, anti-A and anti-B on RBCs
(d) absence of antibodies, anti-A and anti-B in plasma

157. In a cross between a male and female, both heterozygous for sickle-cell anaemia gene, what percentage of the progeny will be diseased?

(a) 50% (b) 75% (c) 25% (d) 100%

158. Which enzyme is responsible for the conversion of inactive fibrinogens to fibrins?

(a) Thrombin (b) Renin
(c) Epinephrine (d) Thrombokinase

159. The partial pressures (in mm Hg) of oxygen (O_2) and carbon dioxide (CO_2) at alveoli (the site of diffusion) are

(a) $pO_2 = 104$ and $pCO_2 = 40$
(b) $pO_2 = 40$ and $pCO_2 = 45$
(c) $pO_2 = 95$ and $pCO_2 = 40$
(d) $pO_2 = 159$ and $pCO_2 = 0.3$

160. Chronic auto immune disorder affecting neuro muscular junction leading to fatigue, weakening and paralysis of skeletal muscle is called as

(a) arthritis (b) muscular dystrophy
(c) myasthenia gravis (d) gout

161. Which is the "only enzyme" that has "capability" to catalyse initiation, elongation and termination in the process of transcription in prokaryotes?

(a) DNA-dependent DNA polymerase
(b) DNA-dependent RNA polymerase
(c) DNA ligase
(d) DNase

162. Which of the following RNAs is not required for the synthesis of protein ?

(a) *m*RNA (b) *t*RNA (c) *r*RNA (d) *si*RNA

163. Which one of the following is an example of hormone releasing IUD?

(a) Cu-T (b) LNG-20
(c) Cu-7 (d) Multiload-375

164. If adenine makes 30% of the DNA molecule, what will be the percentage of thymine, guanine and cytosine in it?

(a) T : 20, G : 30, C : 20 (b) T : 20, G : 20, C : 30
(c) T : 30, G : 20, C : 20 (d) T : 20, G : 25, C : 25

165. Match the List-I with List-II.

	List-I		List-II
A.	*Aspergillus niger*	1.	Acetic Acid
B.	*Acetobacter aceti*	2.	Lactic Acid
C.	*Clostridium butylicum*	3.	Citric Acid
D.	*Lactobacillus*	4.	Butyric Acid

Choose the correct answer from the options given below.

	A	B	C	D		A	B	C	D
(a)	3	1	4	2	(b)	1	2	3	4
(c)	2	3	1	4	(d)	4	2	1	3

166. Read the following statements.

I. Metagenesis is observed in helminths.
II. Echinoderms are triploblastic and coelomate animals.
III. Round worms have organ-system level of body organisation.
IV. Comb plates present in ctenophores help in digestion.
V. Water vascular system is characteristic of echinoderms.

Choose the correct answer from the options given below.

(a) III, IV and V are correct
(b) I, II and III are correct
(c) I, IV and V are correct
(d) II, III and V are correct

167. Receptors for sperm binding in mammals are present on

(a) corona radiata (b) vitelline membrane
(c) perivitelline space (d) zona pellucida

168. Match the List-I with List-II.

	List-I		List-II
A.	Metamerism	1.	Coelenterata
B.	Canal system	2.	Ctenophora
C.	Comb plates	3.	Annelida
D.	Cnidoblasts	4.	Porifera

Choose the correct answer from the options given below.

	A	B	C	D		A	B	C	D
(a)	4	3	1	2	(b)	3	4	1	2
(c)	3	4	2	1	(d)	4	1	2	3

169. Erythropoietin hormone which stimulates RBC formation is produced by

(a) alpha cells of pancreas
(b) the cells of rostral adenohypophysis
(c) the cells of bone marrow
(d) juxtaglomerular cells of the kidney

170. Veneral diseases can spread through

I. Using sterile needles.
II. Transfusion of blood from infected person.
III. Infected mother to foetus.
IV. Kissing.
V. Inheritance.

Choose the correct answer from the options given below

(a) I, II and III (b) II, III and IV
(c) II and III (d) I and III

171. Which of the following characteristic is incorrect with respect to cockroach?

(a) A ring of gastric caeca is present at the junction of midgut and hindgut
(b) Hypopharynx lies within the cavity enclosed by the mouth parts
(c) In females, 7th- 9th sterna together form a genital pouch
(d) 10th abdominal segment in both sexes, bears a pair of anal cerci

172. Match the following.

	List-I		List-II
A.	*Physalia*	1.	Pearl oyster
B.	*Limulus*	2.	Portuguese Man of War
C.	*Ancylostoma*	3.	Living fossil
D.	*Pinctada*	4.	Hookworm

Choose the correct answer from the options given below.

	A	B	C	D		A	B	C	D
(a)	2	3	1	4	(b)	4	1	3	2
(c)	2	3	4	1	(d)	1	4	3	2

173. Which one of the following organisms bears hollow and pneumatic long bones?

(a) *Neophron* (b) *Hemidactylus*
(c) *Macropus* (d) *Ornithorhynchus*

174. The centriole undergoes duplication during

(a) S-phase (b) prophase
(c) metaphase (d) G_2-phase

175. During the process of gene amplification using PCR, if very high temperature is not maintained in the beginning, then which of the following steps of PCR will be affected first?

(a) Annealing
(b) Extension
(c) Denaturation
(d) Ligation

176. Which of the following is not an objective of biofortification in crops?

(a) Improve protein content
(b) Improve resistance to diseases
(c) Improve vitamin content
(d) Improve micronutrient and mineral content

177 Dobson units are used to measure thickness of

(a) CFCs (b) stratosphere
(c) ozone (d) troposphere

178. Sphincter of Oddi is present at

(a) ileo-caecal junction
(b) junction of hepato-pancreatic duct and duodenum
(c) gastro-oesophageal junction
(d) junction of jejunum and duodenum

179. Select the favourable conditions required for the formation of oxyhaemoglobin at the alveoli.

(a) High pO_2, low pCO_2, less H^+, lower temperature
(b) Low pO_2, high pCO_2, more H^+, higher temperature
(c) High pO_2, high pCO_2, less H^+, higher temperature
(d) Low pO_2, low pCO_2, more H^+, higher temperature

180. Identify the incorrect pair.

(a) Alkaloids - Codeine
(b) Toxin - Abrin
(c) Lectins - Concanavalin-A
(d) Drugs - Ricin

181. Which of the following statements wrongly represents the nature of smooth muscle?

(a) These muscles have no striations
(b) They are involuntary muscles
(c) Communication among the cells is performed by intercalated discs
(d) These muscles are present in the wall of blood vessels

182. For effective treatment of the disease, early diagnosis and understanding its pathophysiology is very important. Which of the following molecular diagnostic technique is very useful for early detection?

(a) Western Blotting Technique
(b) Southern Blotting Technique
(c) ELISA Technique
(d) Hybridisation Technique

183. Match the List-I with List-II.

	List-I		List-II
A.	Vaults	1.	Entry of sperm through cervix is blocked
B.	IUDs	2.	Removal of vas deferens
C.	Vasectomy	3.	Phagocytosis of sperms within the uterus
D.	Tubectomy	4.	Removal of Fallopian tube

Choose the correct answer from the options given below.

	A	B	C	D		A	B	C	D
(a)	4	2	1	3	(b)	1	3	2	4
(c)	2	4	3	1	(d)	3	1	4	2

184. The organelles that are included in the endomembrane system are

(a) endoplasmic reticulum, mitochondria, ribosomes and lysosomes
(b) endoplasmic reticulum, Golgi complex, lysosomes and vacuoles
(c) Golgi complex, mitochondria, ribosomes and lysosomes
(d) Golgi complex, endoplasmic reticulum, mitochondria and lysosomes

185. Which stage of meiotic prophase shows terminalisation of chiasmata as its distinctive feature?

(a) Leptotene (b) Zygotene
(c) Diakinesis (d) Pachytene

Section-B

186. Which of these is not an important component of initiation of parturition in humans?

(a) Increase in oestrogen and progesterone ratio
(b) Synthesis of prostaglandins
(c) Release of oxytocin
(d) Release of prolactin

187. Which of the following is not a step in Multiple Ovulation Embryo Transfer Technology (MOET)?

(a) Cow is administered hormone having LH like activity for super ovulation
(b) Cow yields about 6-8 eggs at a time
(c) Cow is fertilised by artificial insemination
(d) Fertilised eggs are transferred to surrogate mothers at 8-32 cell stage

188. Match the List - I with List-II.

	List-I		List-II
A.	Allen's rule	1.	Kangaroo rat
B.	Physiological adaptation	2.	Desert lizard
C.	Behavioural adaptation	3.	Marine fish at depth
D.	Biochemical adaptation	4.	Polar seal

Choose the correct answer from the options given below

	A	B	C	D		A	B	C	D
(a)	4	2	3	1	(b)	4	1	3	2
(c)	4	1	2	3	(d)	4	3	2	1

189. **Assertion (A)** A person goes to high altitude and experiences 'altitude sickness' with symptoms like breathing difficulty and heart palpitations.

Reason (R) Due to low atmospheric pressure at high altitude, the body does not get sufficient oxygen.

In the light of the above statements, choose the correct answer from the options given below.

(a) Both A and R are true and R is the correct explanation of A
(b) Both A and R are true, but R is not the correct explanation of A
(c) A is true, but R is false
(d) A is false, but R is true

190. Following are the statements with reference to lipids.

I. Lipids having only single bonds are called unsaturated fatty acids.
II. Lecithin is a phospholipid.
III. Trihydroxy propane is glycerol.
IV. Palmitic acid has 20 carbon atoms including carboxyl carbon.

V. Arachidonic acid has 16 carbon atoms.

Choose the correct answer from the options given below

(a) I and III (b) III and IV
(c) II and III (d) II and V

191. Match the List - I with List - II.

	List-I		List-II
A.	Scapula	1.	Cartilaginous joints
B.	Cranium	2.	Flat bone
C.	Sternum	3.	Fibrous joints
D.	Vertebral column	4.	Triangular flat bone

Choose the correct answer from the options given below.

	A	B	C	D		A	B	C	D
(a)	1	3	2	4	(b)	2	3	4	1
(c)	4	2	3	1	(d)	4	3	2	1

192. Identify the types of cell junctions that help to stop the leakage of the substances across a tissue and facilitation of communication with neighbouring cells *via* rapid transfer of ions and molecules.

(a) Gap junctions and adhering junctions, respectively
(b) Tight junctions and gap junctions, respectively.
(c) Adhering junction and tight junctions, respectively
(d) Adhering junctions and gap junctions, respectively

193. **Statement I** The condon 'AUG' codes for methionine and phenylalanine.

Statement II 'AAA' and 'AAG' both codons code for the amino acid lysine.

In the light of the above statements, choose the correct answer from the options given below.

(a) Both statement I and statement II are true
(b) Both statement I and statement II are false
(c) Statement I is true, but statement II is false
(d) Statement I is false, but statement II is true

194. Which of the following secretes the hormone, relaxin, during the later phase of pregnancy?

(a) Graafian follicle (b) Corpus luteum
(c) Foetus (d) Uterus

195. Following are the statements about prostomium of earthworm.

I. It serves as a covering for mouth.
II. It helps to open cracks in the soil into which it can crawl.
III. It is one of the sensory structures.
IV. It is the first body segment.

Choose the correct answer from the options given below

(a) I, II and III are correct
(b) I, II and IV are correct
(c) I, II, III and IV are correct
(d) II and III are correct

196. Which one of the following statements about histones is wrong?

(a) Histones are organised to form a unit of 8 molecules.
(b) The pH of histones is slightly acidic
(c) Histones are rich in amino acids lysine and arginine
(d) Histones carry positive charge in the side chain

197. During muscular contraction, which of the following events occur?

I. 'H' zone disappears
II. 'A' band widens
III. 'I' band reduces in width
IV. Myosine hydrolyses ATP, releasing the ADP and Pi
V. Z-lines attached to actins are pulled inwards.

Choose the correct answer from the options given below.

(a) I, III, IV and V
(b) I, II, III and IV
(c) II, III, IV and V
(d) II, IV, V and I

198. The Adenosine deaminase deficiency results into

(a) dysfunction of immune system
(b) Parkinson's disease
(c) digestive disorder
(d) Addison's disease

199. Match the List-I with List-II.

	List-I		List-II
A.	Adaptive radiation	1.	Selection of resistant radiation varieties due to excessive use of herbicides and pesticides
B.	Convergent evolution	2.	Bones of forelimbs in man and whale
C.	Divergent evolution	3.	Wings of butterfly and bird
D.	Evolution by anthropogenic action	4.	Darwin Finches

Choose the correct answer from the options given below.

	A	B	C	D		A	B	C	D
(a)	4	3	2	1	(b)	3	2	1	4
(c)	2	1	4	3	(d)	1	4	3	2

200. Match the List-I with List -II.

	List-I		List-II
A.	Filariasis	1.	*Haemophilus influenzae*
B.	Amoebiasis	2.	*Trichophyton*
C.	Pneumonia	3.	*Wuchereria bancrofti*
D.	Ringworm	4.	*Entamoeba histolytica*

Choose the correct answer from the options given below.

	A	B	C	D		A	B	C	D
(a)	4	1	3	2	(b)	3	4	1	2
(c)	1	2	4	3	(d)	2	3	1	4

Answers

Physics

1.	*(d)*	2.	*(a)*	3.	*(b)*	4.	*(a)*	5.	*(c)*	6.	*(b)*	7.	*(c)*	8.	*(a)*	9.	*(c)*	10.	*(d)*